Graphs, gradients and intercepts

This task is about the gradient and the intercept of graphs.

a) Select the graph that shows a gradient bigger than 1, and a positive y-intercept.

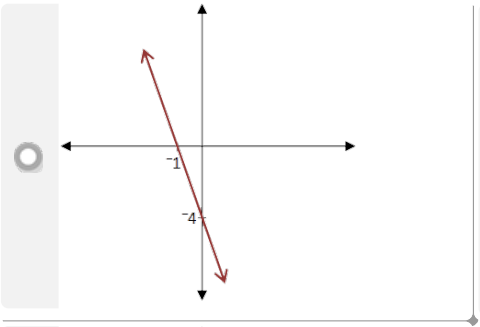

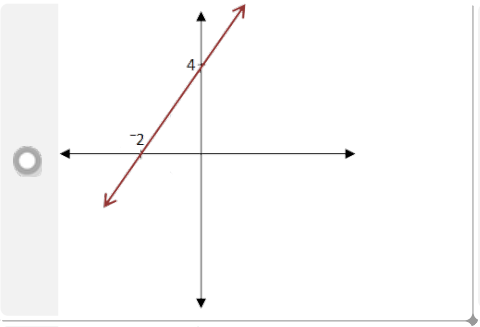

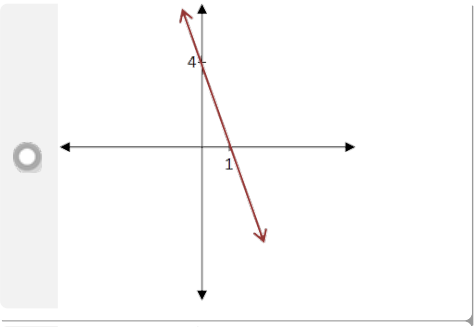

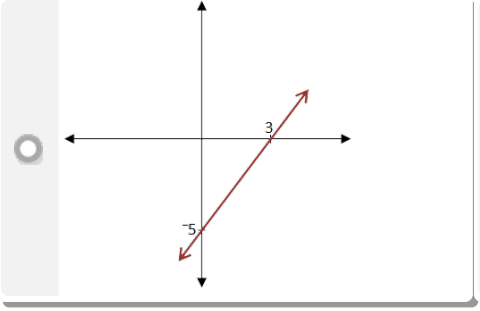

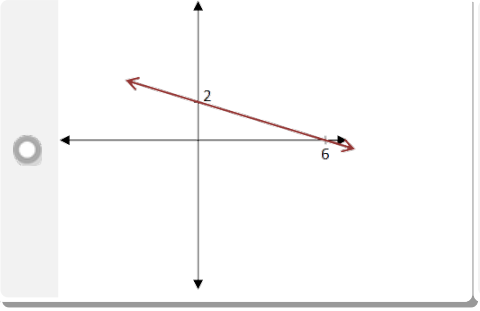

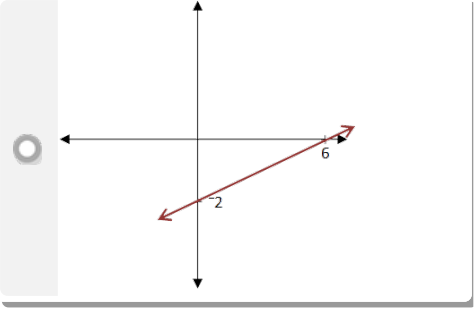

b) Select the graph that shows a gradient bigger than 1, and a negative y-intercept.

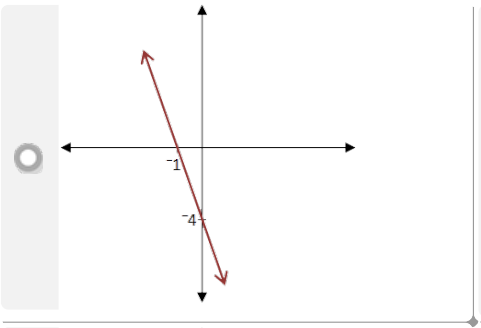

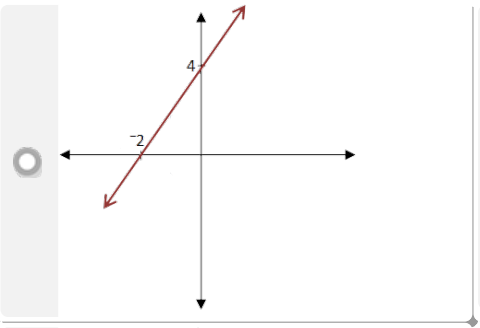

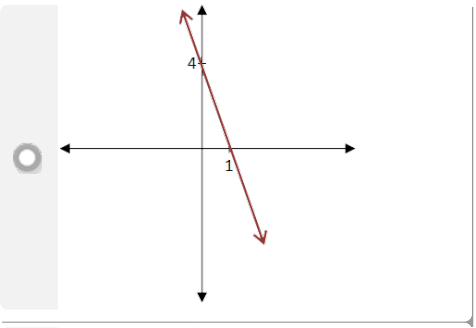

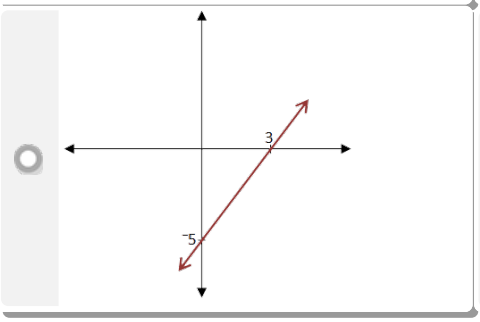

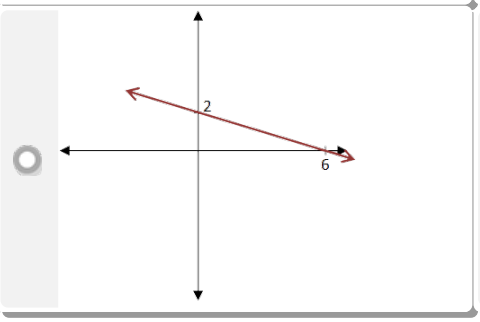

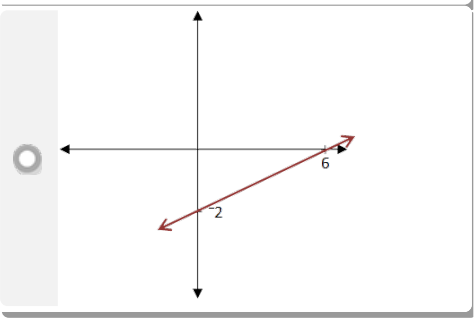

c) Select the graph that shows a gradient between -1 and 0, with positive y-intercept.

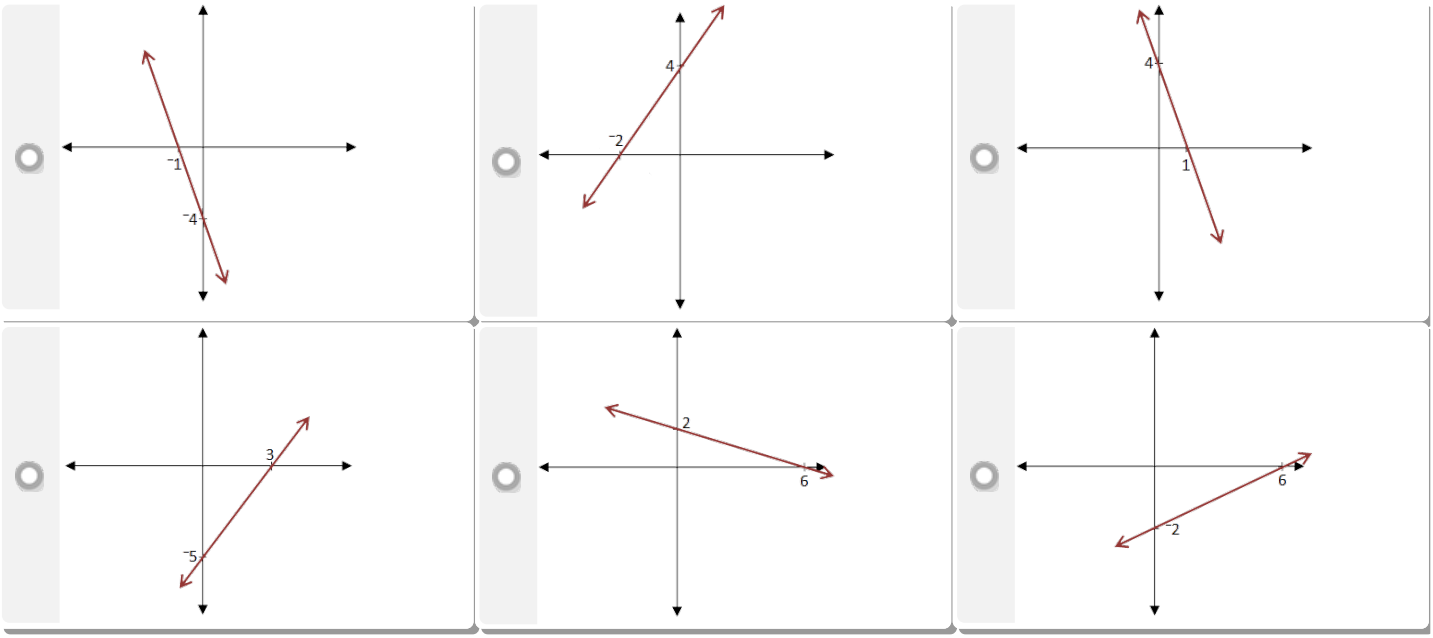

d) Select the graph that shows a gradient less than -1, and a negative y-intercept.

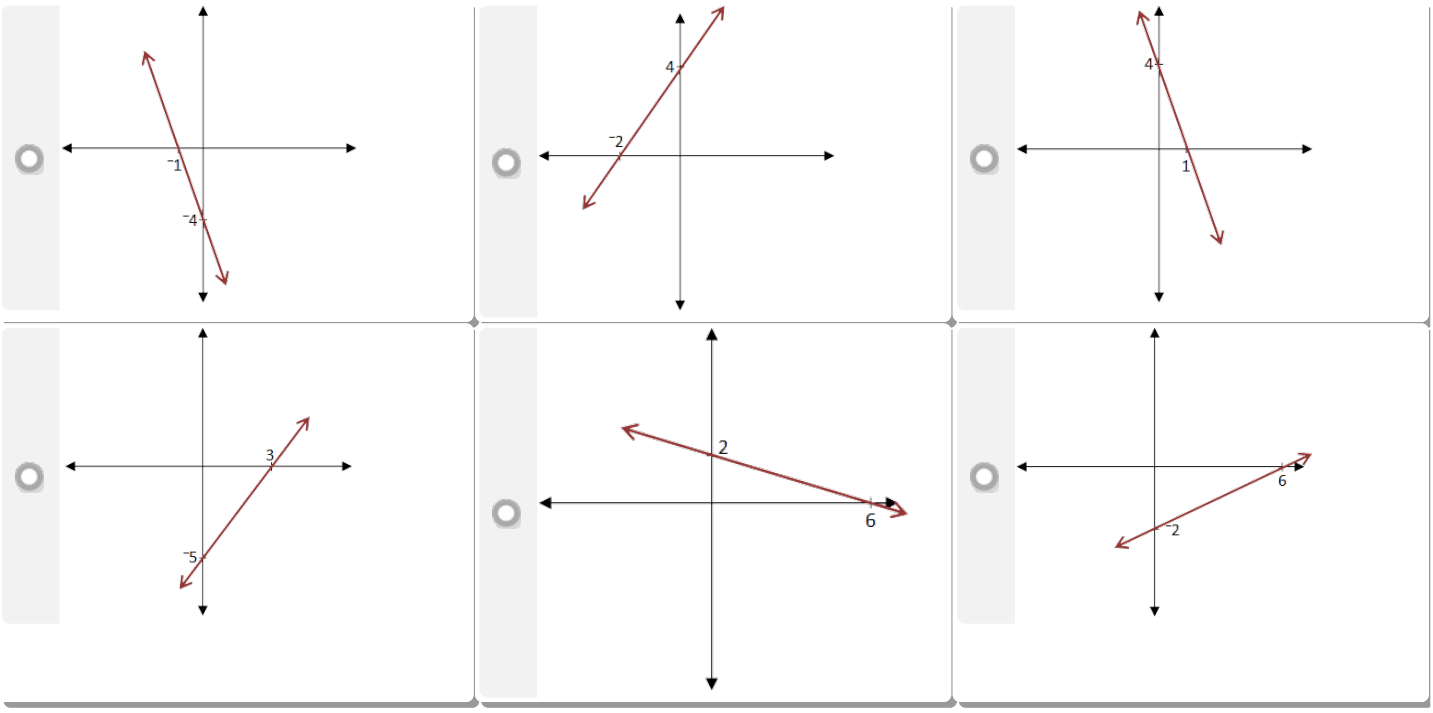

Published on *Assessment Resource Banks* (https://arbs.nzcer.org.nz)