Look at the shapes

This task is about looking at the properties of shapes.

a)

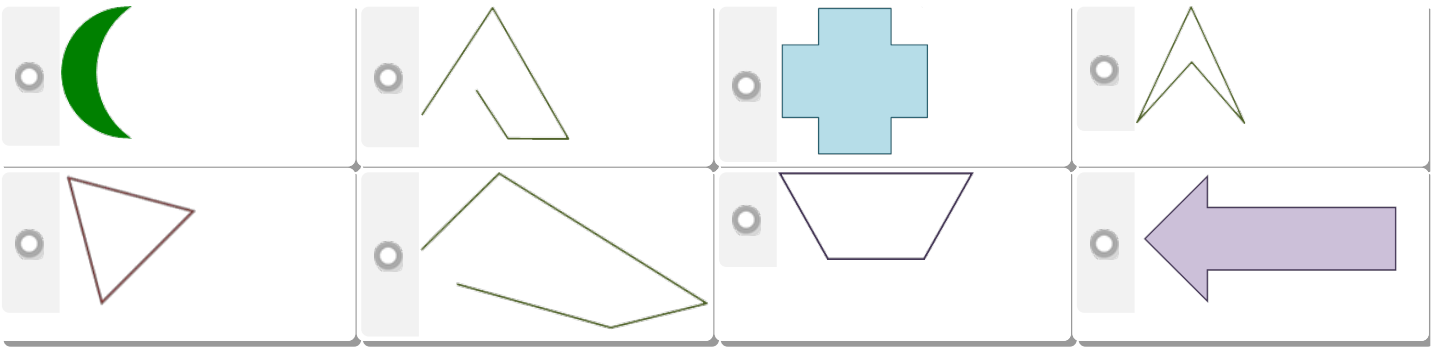

Choose all the **open shapes**.

b)

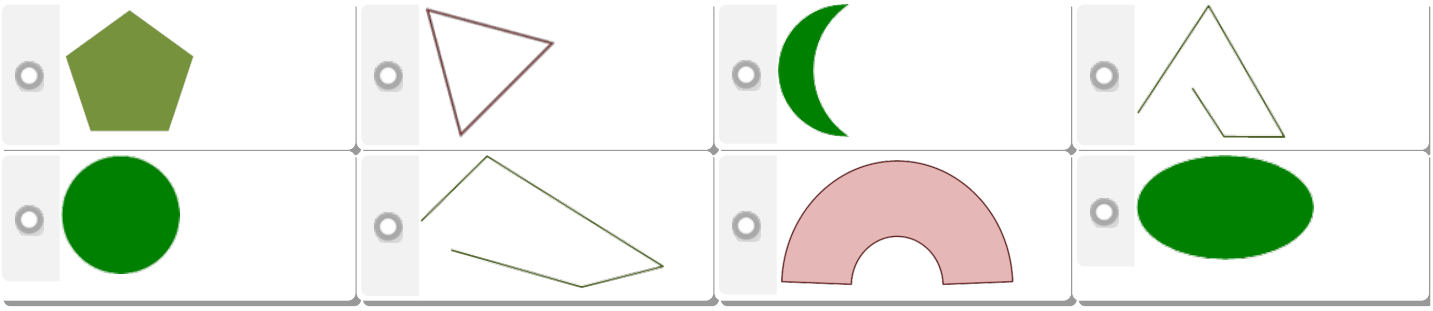

Choose all the shapes that have sides with **curved sides**.

c)

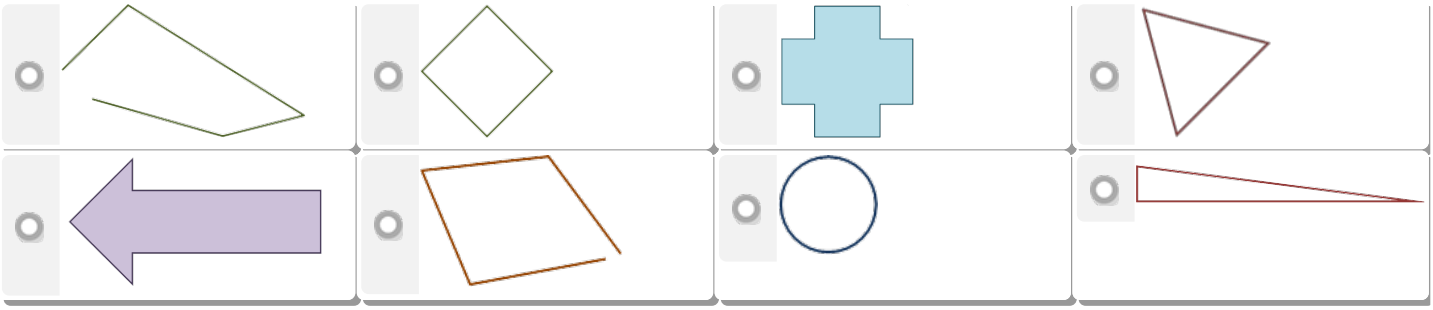

Choose all the shapes that have **right angles**.

d)

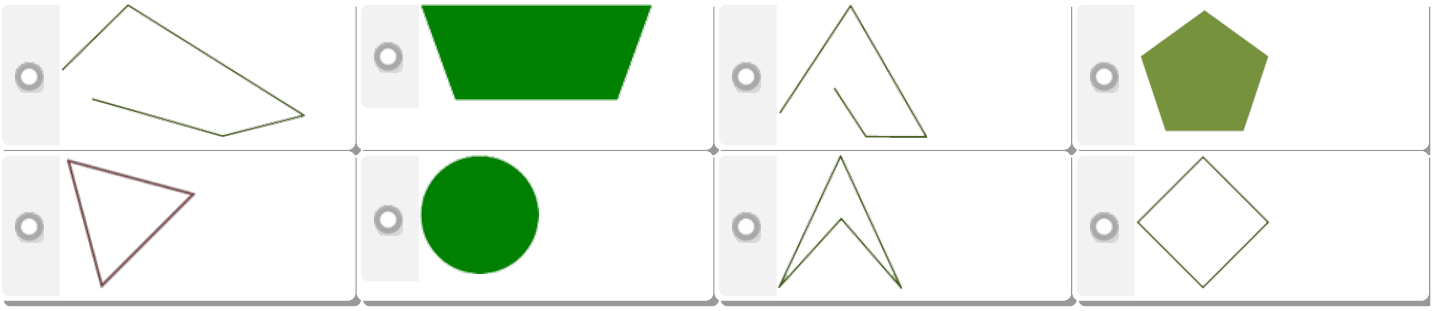

Choose all the shapes with sides that have **parallel sides**.

Published on *Assessment Resource Banks* (https://arbs.nzcer.org.nz)