Correcting mistakes

This task is about correcting measurement mistakes.

Three students gave incorrect answers to questions about area and perimeter.

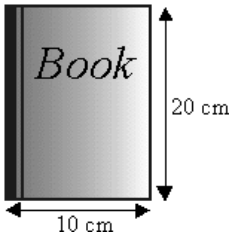

Write down the mistake that each student made.

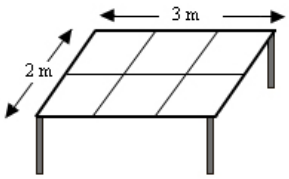

Sophie said, "The perimeter of the book is 30 cm."

What was Sophie's mistake?

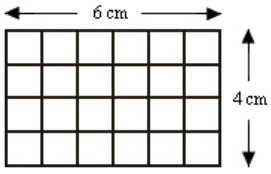

Mike said, "The perimeter of the table top is 6 m."

What was Mike's mistake?

Each square of this pattern is 1 cm^2. Tom said, "The area of the pattern is 20 cm^2."

What was Tom's mistake?

Published on https://newzealandcurriculum.tahurangi.education.govt.nz