Animal graphs

This task is about matching a graph to a tally chart.

a)

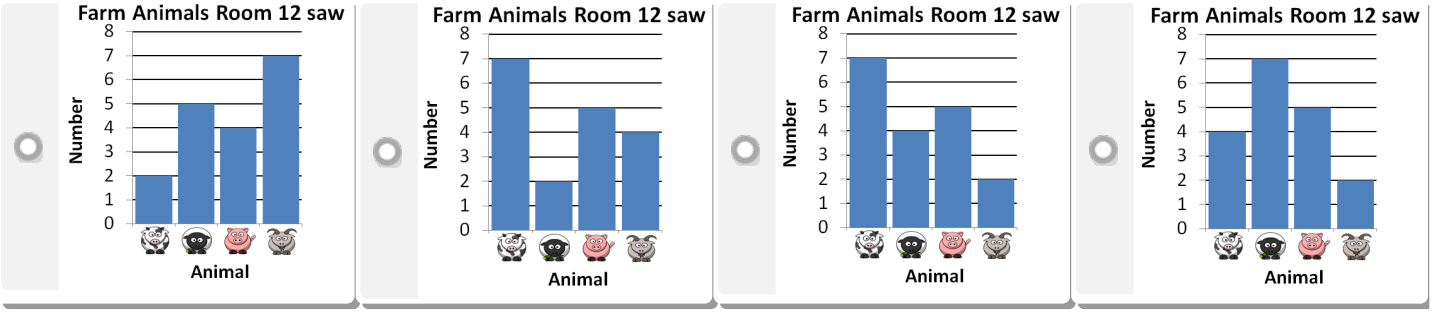

Room 12 made a tally chart of the animals they saw on their farm trip.

Animal	cow	sheep	pig	goat
Number	7	4	5	2

Choose the graph below that correctly shows the information on the tally chart.

b)

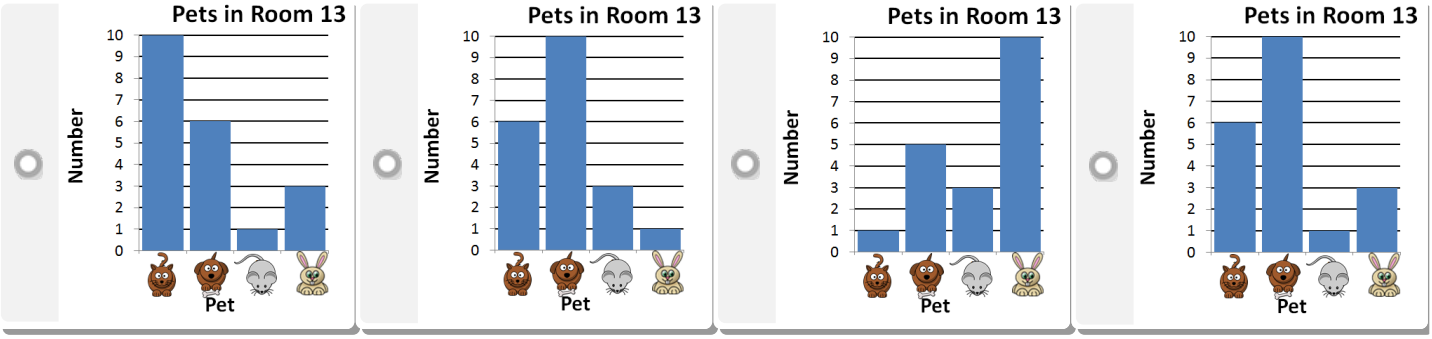

Room 13 made a tally chart of the pets that class members have.

Pet	cat	dog	mouse	rabbit
Number	6	7	3	1

Choose the graph below that correctly shows the information on the tally chart.

c)

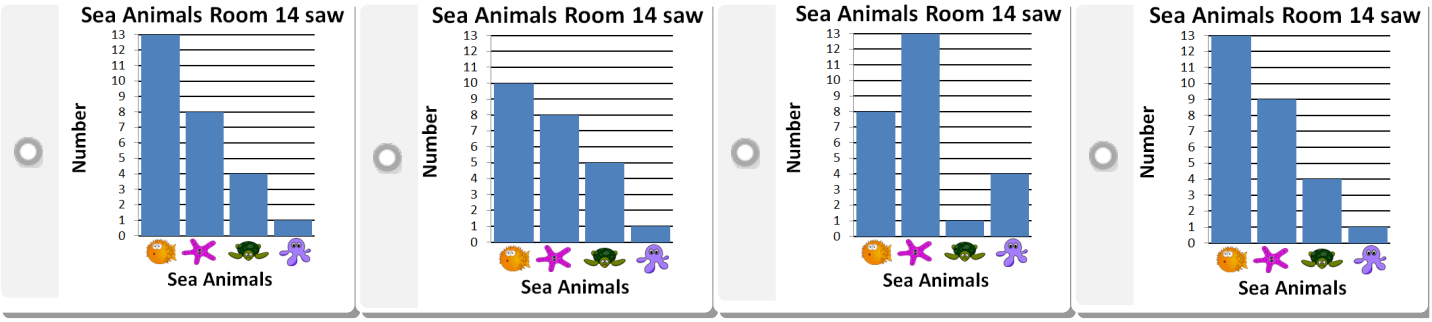

Room 14 made a tally chart of the sea animals they saw at the aquarium.

Animal	fish	starfish	turtle	octopus
Number	9	8	4	1

Choose the graph below that correctly shows the information on the tally chart.

d) Room 15 made a tally chart of the animals they saw at the zoo.

Animal	elephant	giraffe	lion	monkey	zebra
Number	I	III	IIII	卌 卌 卌	卌 I

Choose the graph below that correctly shows the information on the tally chart.

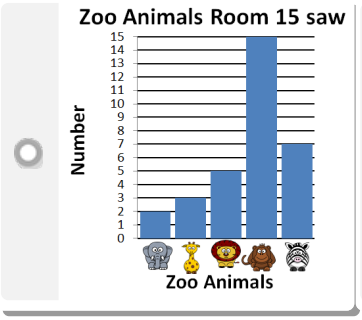

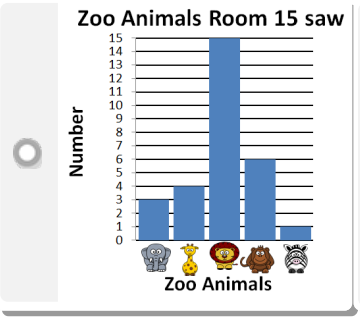

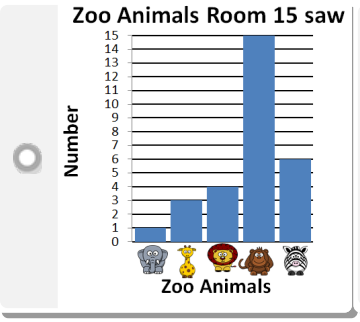

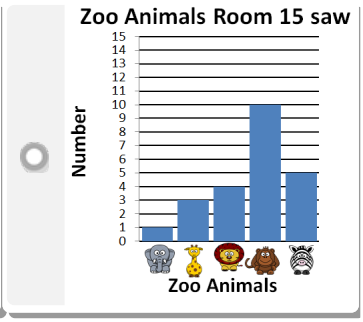

e) Room 16 made a tally chart of the bugs they found on their bug hunt.

Bug	ant	bee	butterfly	ladybird	snail
Number	卌 卌 IIII	卌 卌 IIII	卌 II	IIII	卌

Choose the graph below that correctly shows the information on the tally chart.

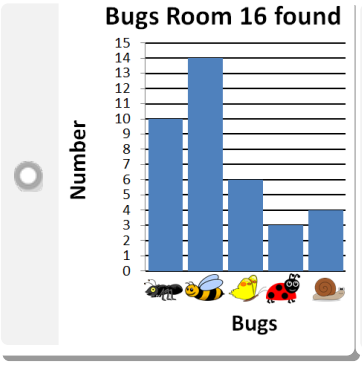

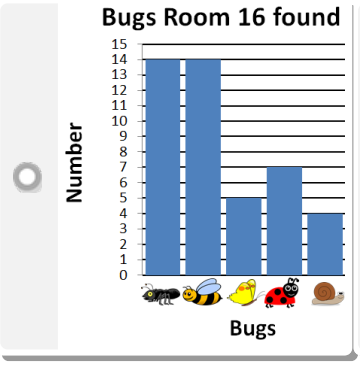

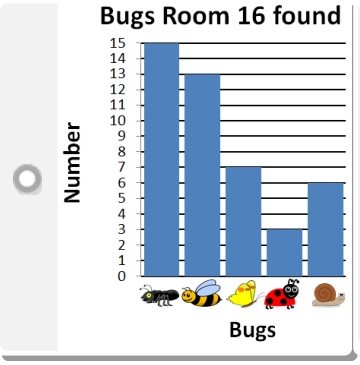

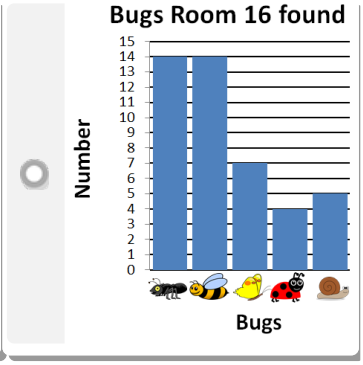

Published on *Assessment Resource Banks* (https://arbs.nzcer.org.nz)