Which graph matches the picture?

This task is about different ways of showing information.

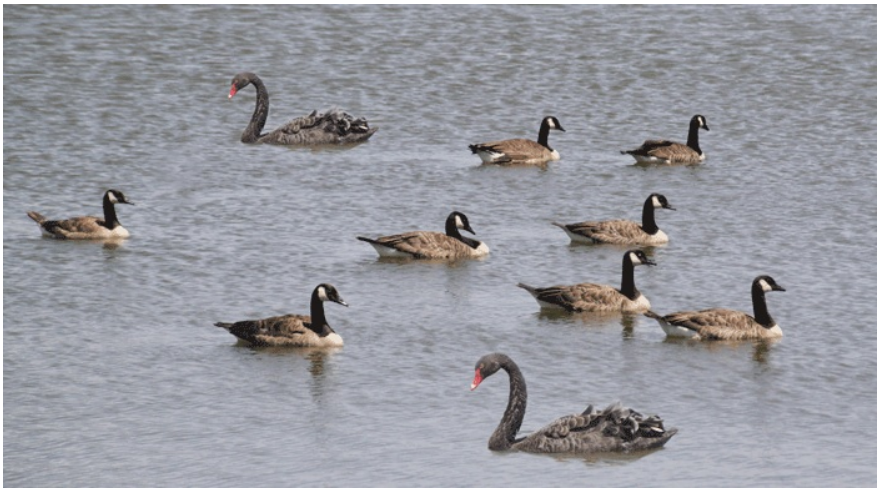

a) i) Look at this picture.
Which of these tally charts shows the number of geese and swans in the picture?
Choose one.

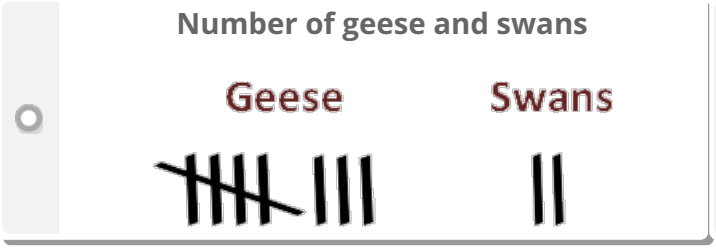

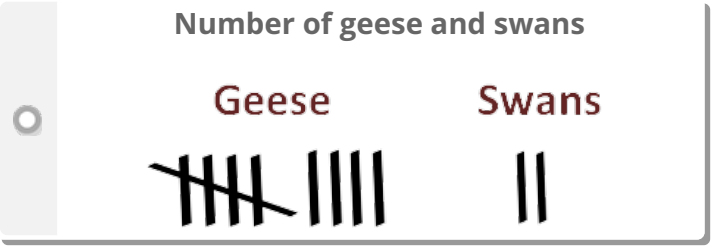

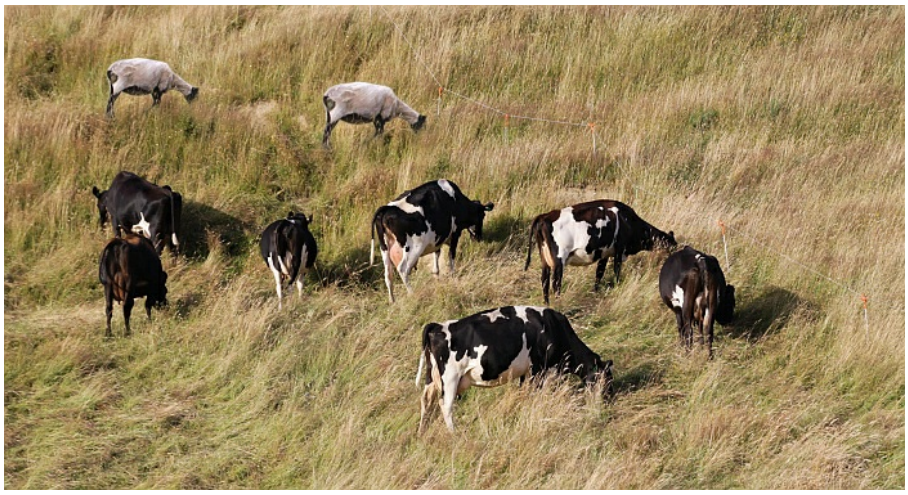

Why did you choose this?

b) i) Look at this picture.
Which of these pictographs shows the number of cows and sheep in the picture? Choose one.

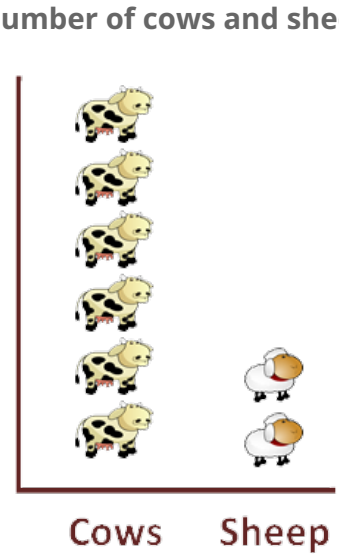

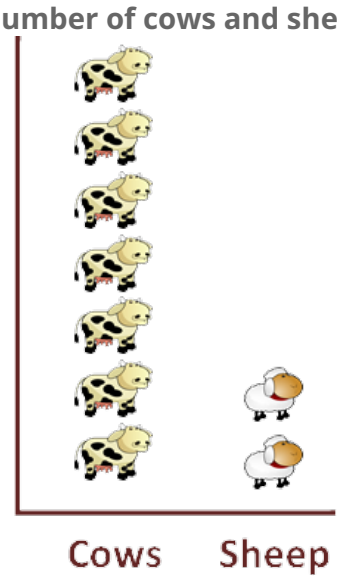

ii)

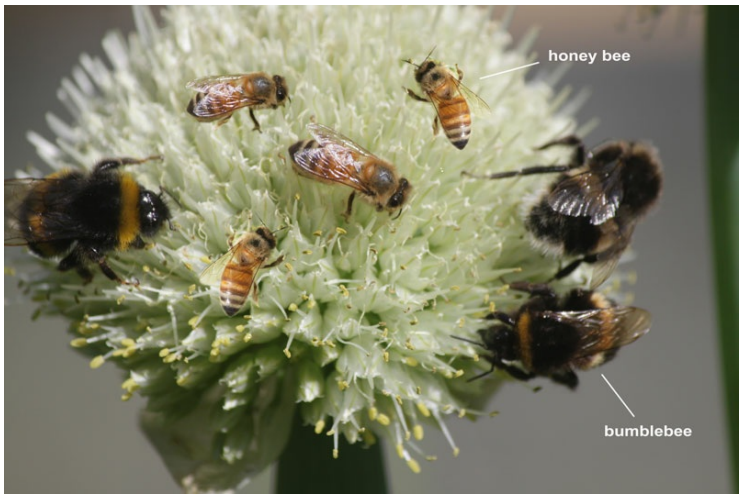

Why did you choose this?

c) i) Look at this picture.
Which of these bar graphs shows the number of bumblebees and honey bees in the picture?

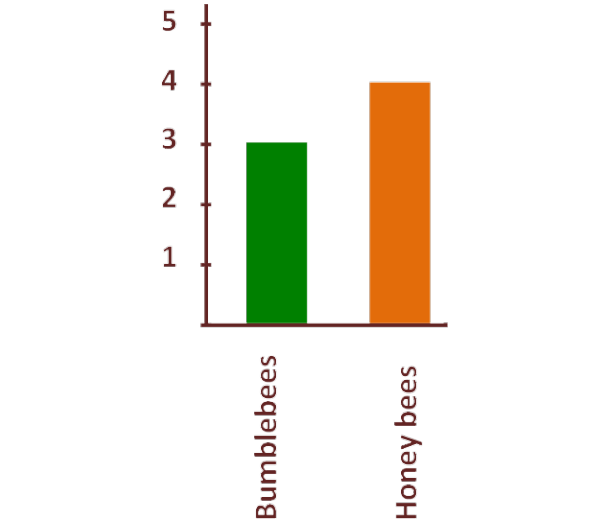

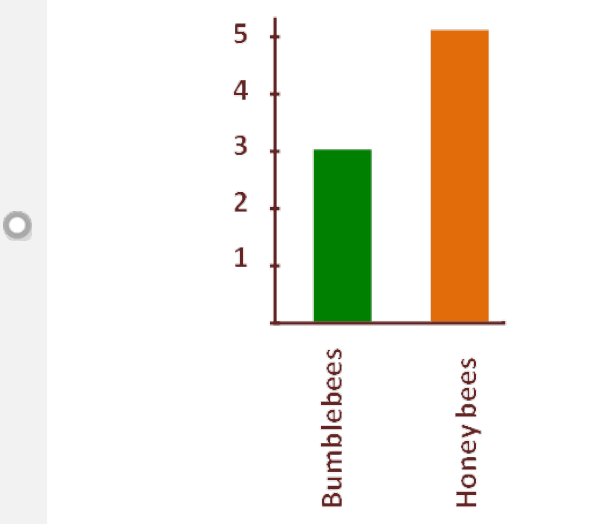

Why did you choose this?

Published on https://newzealandcurriculum.tahurangi.education.govt.nz