Camera shots

This task is about describing types of camera shots and the effects they have.

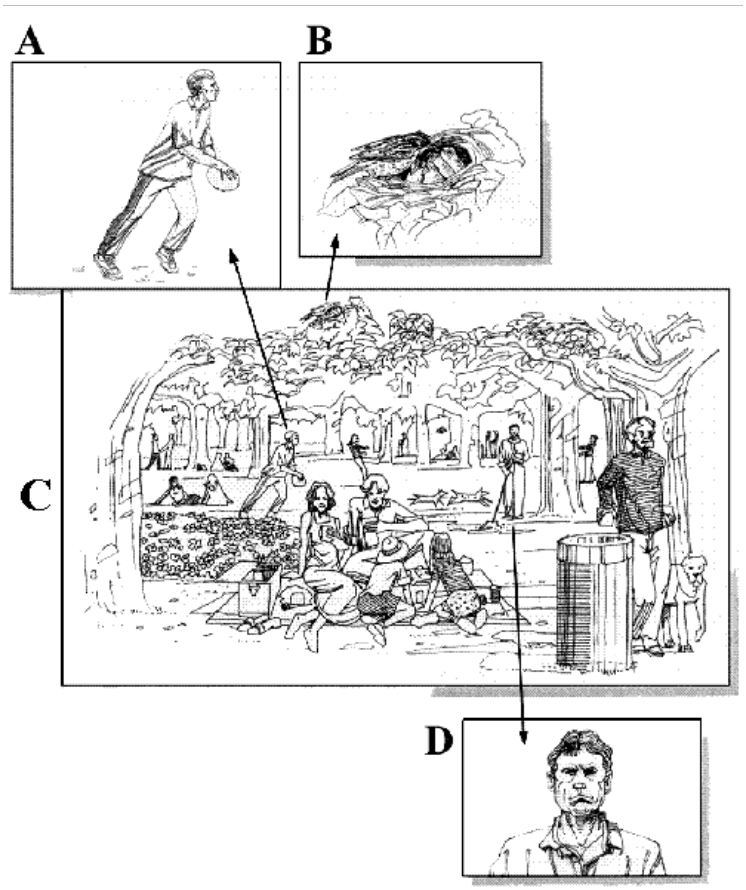

Look at the four different types of camera shots. Select one of the terms from the box to describe each shot shown in pictures A - D. One term will not be needed.

	mid-shot	close-up
long-shot	establishing-shot	two-shot

Shot

A _____ C _____

B _____ D _____

b) Write **two** reasons film makers use different camera shots when they shoot scenes.

i) _____

ii) _____

c) Complete the two sentences on the effects of camera angle.

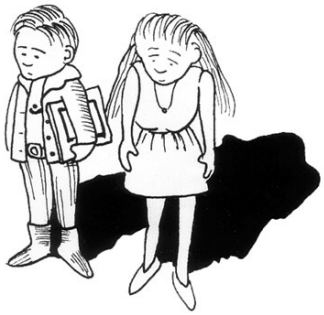

High angle

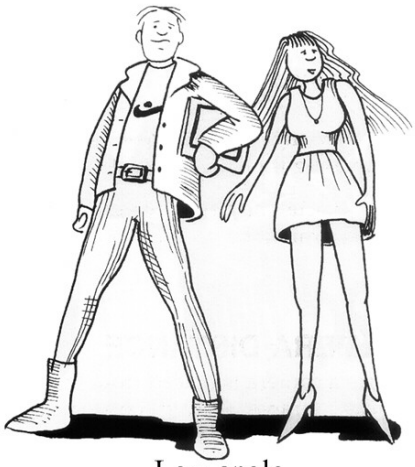

Low angle

i) A high angle shot makes the figures seem _____.

ii) A low angle shot makes the figures seem _____.

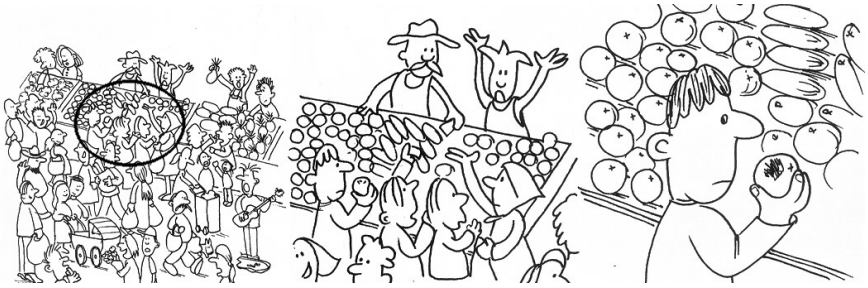

d) What is the effect shown in this sequence of shots called? _____.

Published on https://newzealandcurriculum.tahurangi.education.govt.nz