Bar chart findings

This task is about reading information from a bar graph.

The first question has been completed for you.

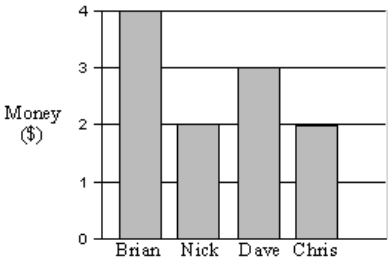

Two things this graph shows about the amount of money saved:

1. Nick and Chris saved the same amount.

2. Brian saved $1 more than Dave.

Money Saved

a)

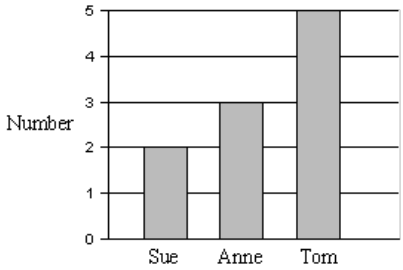

Write **two** things this graph shows about the number of biscuits eaten.

1.

2.

Biscuits Eaten

b)

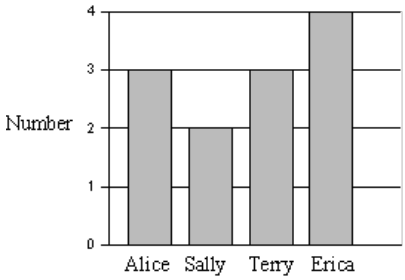

Write **two** things this graph shows about the hours of TV watched.

1.

2.

Hours of TV Watched

Published on *Assessment Resource Banks* (https://arbs.nzcer.org.nz)