Choosing a sport

This task is about constructing a bar graph.

The children in Room 8 were each asked what sport they would like to play next term.

The table shows the numbers.

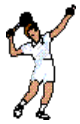	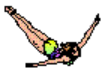	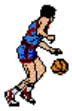	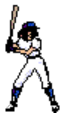	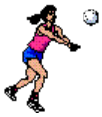
Tennis	**Swimming**	**Basketball**	**Softball**	**Volleyball**
4	6	3	7	8

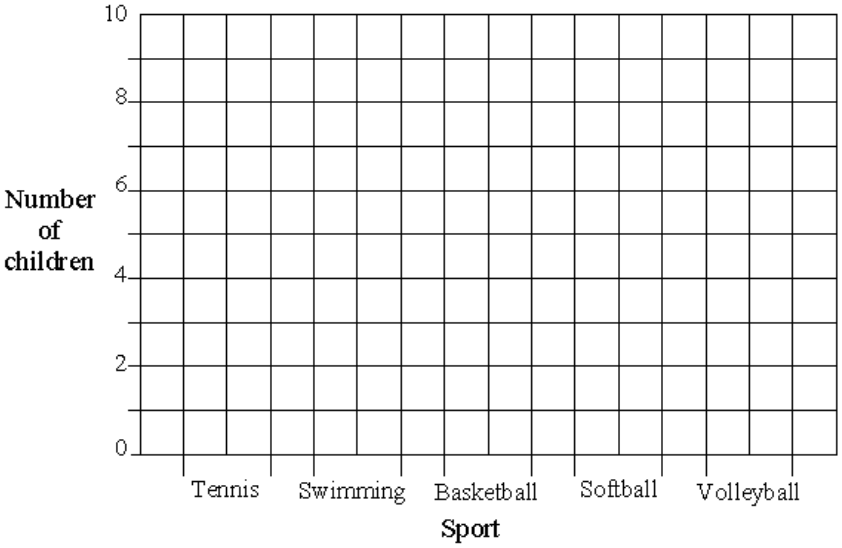

Draw a bar graph below using the numbers in the table.

Remember to give the graph a title.

Title: _____

Published on https://newzealandcurriculum.tahurangi.education.govt.nz