Shading fractions of sets and shapes

This task is about finding fractions of sets and shapes.

a)

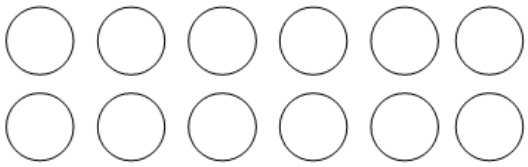

Shade $\frac{1}{4}$ of the set of counters.

b) Shade $\frac{2}{3}$ of each of the three shapes below.

i) 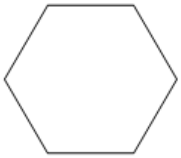

ii) 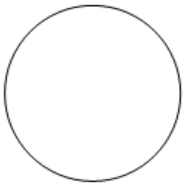

iii) 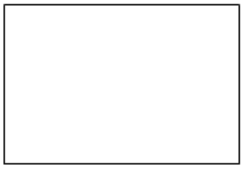

c)

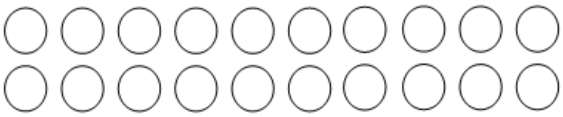

Shade $\frac{3}{5}$ of the set of counters.

d)

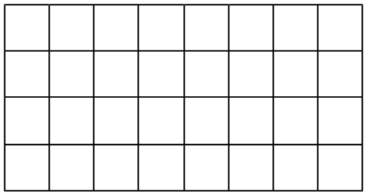

Shade $\frac{5}{8}$ of the grid.

Published on *Assessment Resource Banks* (https://arbs.nzcer.org.nz)