Cooking and preserving

This task is about multiplying with decimal numbers.

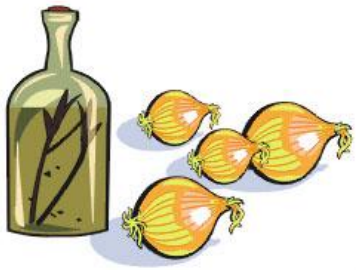

a) Paula is pickling onions. She uses 0.5 litres of vinegar to pickle each kilogram of onions.
If she has 7 litres of vinegar, how many kilograms of onions can she pickle?

[ ] kilograms

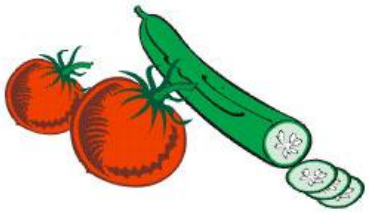

b) Ashley Foods has 24 kilograms of vegetables to make into relish.
If 2 kilograms of vegetables need 0.75 kilograms of sugar,
how many kilograms of sugar will Ashley Foods need?

[ ] kilograms

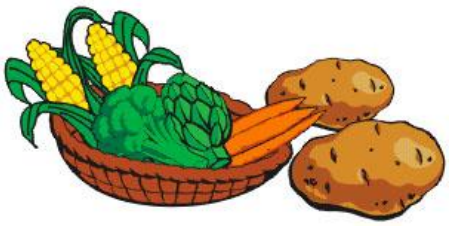

c) Sam needs 450 grams of vegetables to make 1.25 litres of soup.
How many grams of vegetables does he need to make 0.6 litres of soup?

[ ] grams

Published on *Assessment Resource Banks* (https://arbs.nzcer.org.nz)