Student answers

This task is about explaining how some students made mistakes on a maths problem.

In a maths test Room 6 were given this problem:

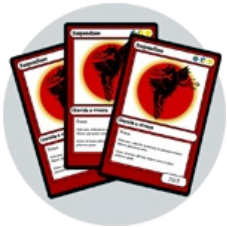

Puawai had 54 trading cards. She gave 18 to her brother.
How many trading cards does Puawai have left?

Each student had a different way of working out the problem. Their workings are shown below:

James	Sarah	Maraea	Sione
54 + 18 = 72	54 - 18 46	54 - 18 = 44	54 - 20 - 2 = 32

Each student has made a mistake. For each student identify what they did wrong.

James

54 + 18 = 72

Explain what James did wrong.

Sarah

$$\begin{array}{r} 54 \\ -\ 18 \\ \hline 46 \end{array}$$

Explain what Sarah did wrong.

Maraea

54 - 18 = 44

Explain what Maraea did wrong.

Sione

54 - 20 - 2 = 32

Explain what Sione did wrong.

Published on *Assessment Resource Banks* (https://arbs.nzcer.org.nz)