# Percentages of beads

**This task is about working out percentages.**

Complete the table below to give the number of each coloured bead in each necklace.

**Necklace A**

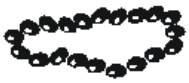

Total of 20 beads of which

- 10% are red
- 70% are blue
- 20% are green

**Necklace B**

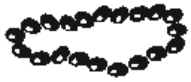

Total of 20 beads of which

- 45% are red
- 35% are blue
- 20% are black

**Necklace C**

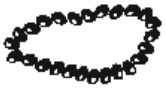

Total of 25 beads of which

- 40% are red
- 20% are blue
- 8% are green
- 32% are black

**Table to Record Answers**

| | **Necklace** | | |
|---|---|---|---|
| **Number of each coloured bead** | **A** | **B** | **C** |
| **Red** | | | |
| **Blue** | | | |
| **Green** | | | |
| **Black** | | | |

Published on https://newzealandcurriculum.tahurangi.education.govt.nz