Using prime numbers

This task is about factorising numbers.

a) The bold numbers below are **sums** of 2 prime numbers.
Write these prime numbers in the circles.

i) 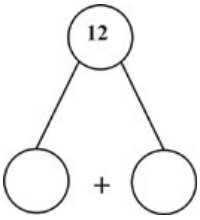

ii) 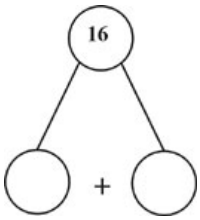

iii) 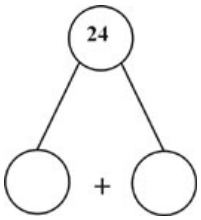

iv) 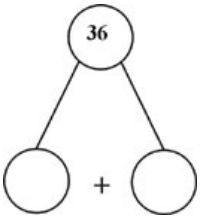

v) 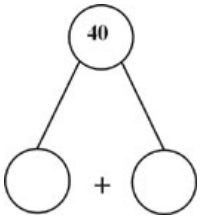

vi) 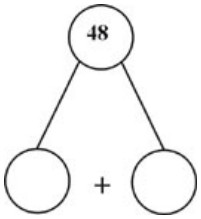

b) The bold numbers below are **products** of 2 prime numbers.
Write these prime numbers in the circles.

i) 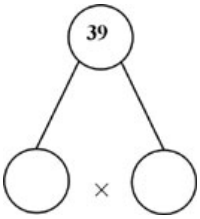

ii) 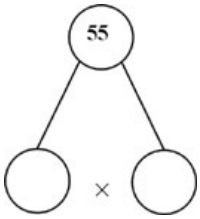

iii) 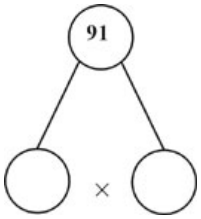

Published on https://newzealandcurriculum.tahurangi.education.govt.nz