Fraction shapes

This task is about dividing a range of shapes into a given fraction.

Draw lines to help you shade the fraction for each shape below.

a)

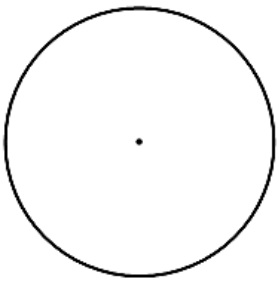

$\frac{1}{4}$ of the circle.

b)

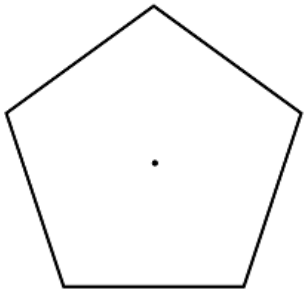

$\frac{1}{5}$ of the pentagon.

c)

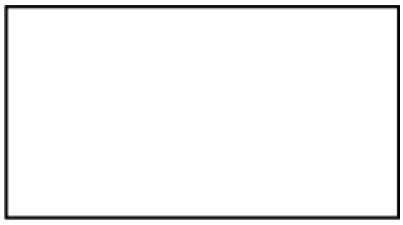

Shade $\frac{1}{7}$ of the rectangle.

d)

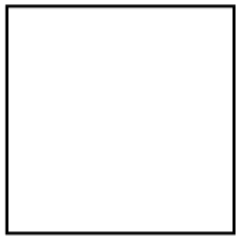

Shade $\frac{1}{3}$of the square.

Published on *Assessment Resource Banks* (https://arbs.nzcer.org.nz)