Skip counting

This task is about skip counting.

a)

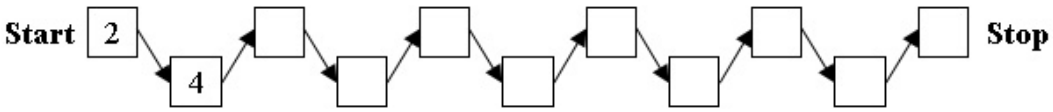

Fill in the boxes along the track below by adding the number 2 each time.

b)

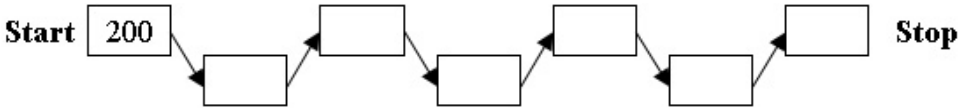

Fill in the boxes below by adding the number 10 each time.

c)

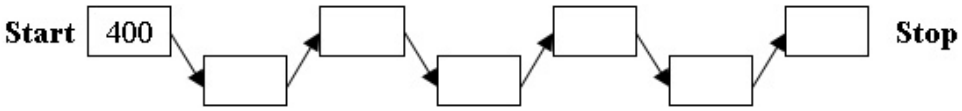

Fill in the boxes below by adding the number 20 each time.

Published on *Assessment Resource Banks* (https://arbs.nzcer.org.nz)