Working with time

This task is about working out time.

a) Jane did her violin practice from 2:40 p.m. until 3:10 p.m.

i)

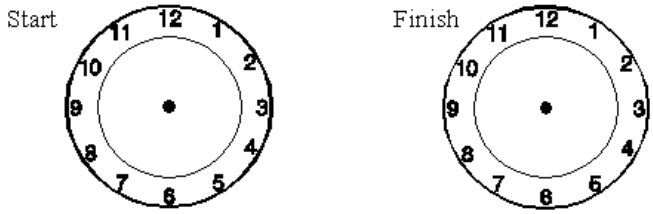

Show her start and finish times on the clocks below.

ii) How long did Jane practice for? _____

b)

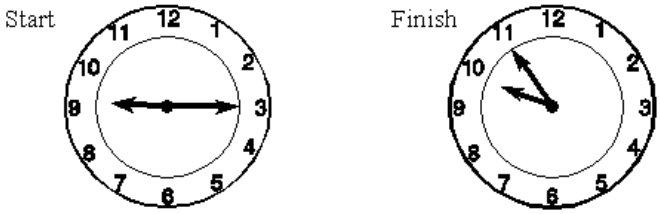

The clocks below show when Katie started and finished her art class.

i) Show her start and finish times on the digital clocks below.

Start **Finish**

ii) How long was Katie's art class for? _____

Published on *Assessment Resource Banks* (https://arbs.nzcer.org.nz)