Show the time

This task is about showing time.

a) In Room 5 the children have music from 1:30 p.m. until 2:00 p.m.

How much time is this? _____

b)

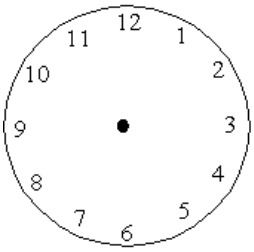

The children did art for one hour. They finished at 3:00 p.m. On the clock below draw the time they **started** art.

c)

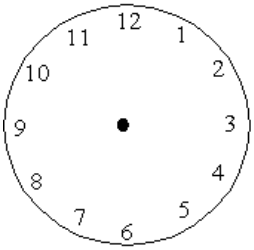

Maths ended at 11:30 a.m. On the clock below draw the time maths ended.

d)

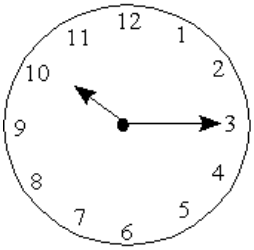

The clock below shows when the children's reading time started.

What time does it show? _____

Published on *Assessment Resource Banks* (https://arbs.nzcer.org.nz)