Packing boxes

This task is about working out volume.

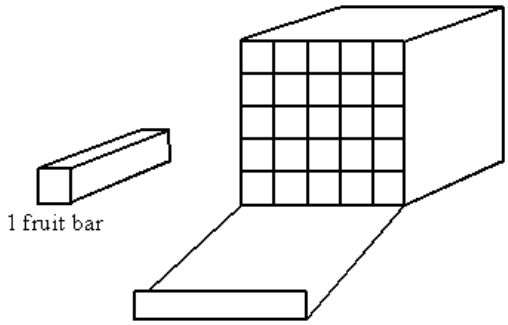

a)

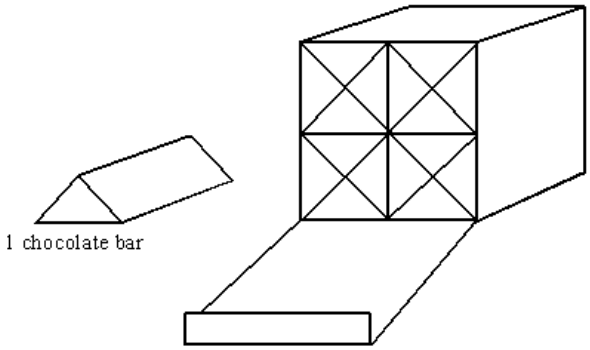

How many fruit bars are in the box above?

b)

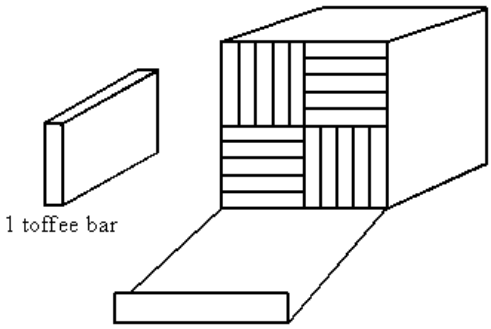

How many chocolate bars are in the box above?

c) How many toffee bars are in the box above?

Published on *Assessment Resource Banks* (https://arbs.nzcer.org.nz)