Reading scales II

This task is about reading scales.

Perri is baking a cake.

a)

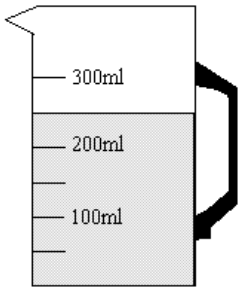

He pours the milk into a jug.

How much milk is in the jug? _____ ml

b)

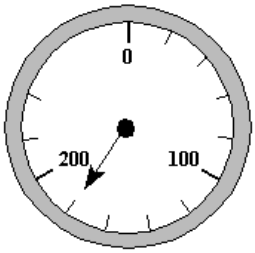

Perri sets the temperature dial on the oven.

What is the temperature showing on the dial? _____ °C

c)

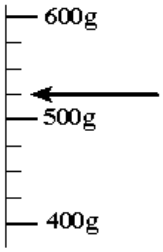

Perri weighs the flour on the scales.

How much flour is on the scales? _____ g

Published on *Assessment Resource Banks* (https://arbs.nzcer.org.nz)