Area of shapes III

This task is about working out the area of shapes.

a)

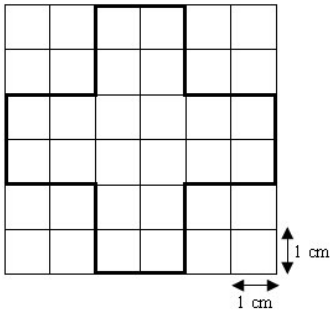

What is the area of the cross?

(**A**) 16 cm^2

(**B**) 20 cm^2

(**C**) 24 cm^2

(**D**) 36 cm^2.

b)

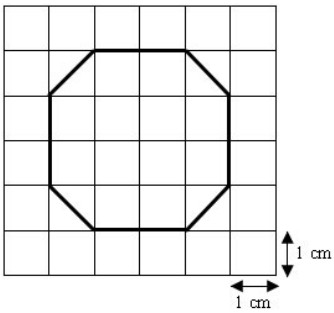

What is the area of the octagon?

(**A**) 10 cm^2

(**B**) 12 cm^2

(**C**) 14 cm^2

(**D**) 16 cm^2.

c)

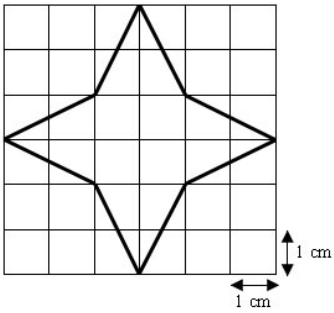

What is the area of the star?

(**A**) 8 cm^2

(**B**) 12 cm^2

(**C**) 16 cm^2

(**D**) 20 cm^2.

Published on *Assessment Resource Banks* (https://arbs.nzcer.org.nz)