Showing transformations

This task is about drawing transformations.

Using the shape given, draw each of the following transformations on the grids.

a)

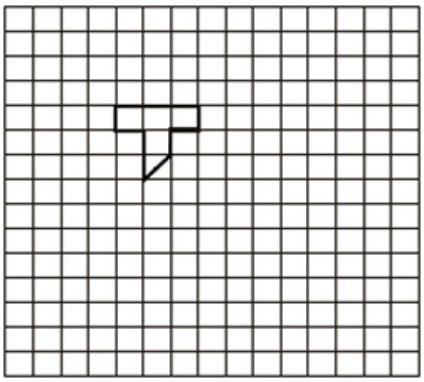

Draw a **translation** of the shape below.

b)

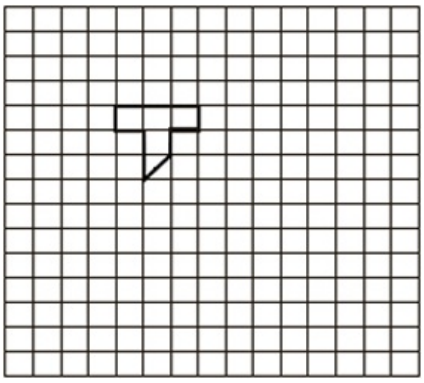

Draw a **reflection** of the shape below.

c)

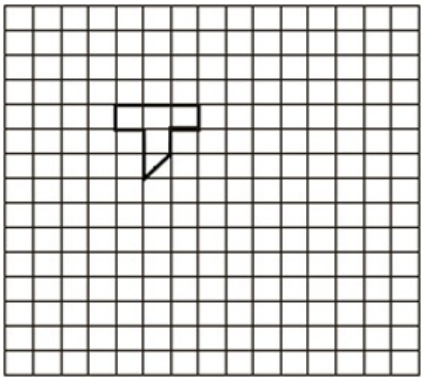

Draw a **rotation** of the shape below.

Published on *Assessment Resource Banks* (https://arbs.nzcer.org.nz)