Enlarging shapes III

This task is about enlargement and scale factors.

Draw what each shape would look like when it is **enlarged**.

a)

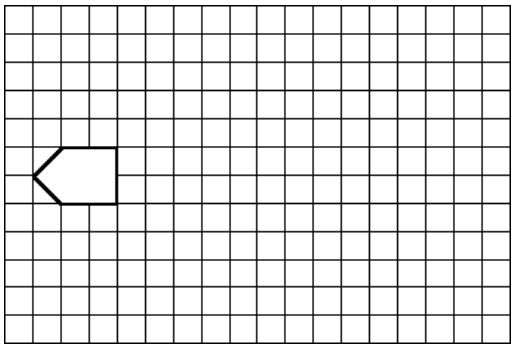

Enlarge this shape by a **scale factor of 2**.

b)

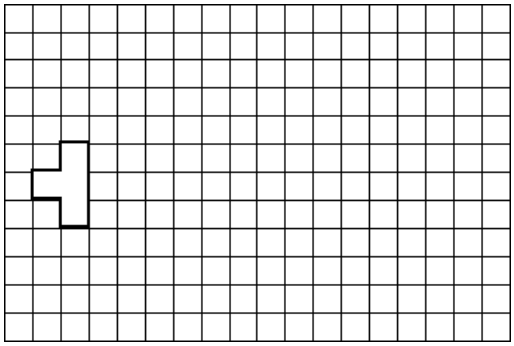

Enlarge this shape by a **scale factor of 3**.

c)

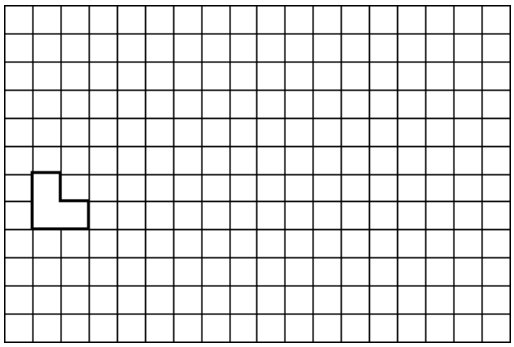

Enlarge this shape by a **scale factor of 4**.

Published on *Assessment Resource Banks* (https://arbs.nzcer.org.nz)