# Reflecting shapes II

**This task is about drawing reflections.**

a)

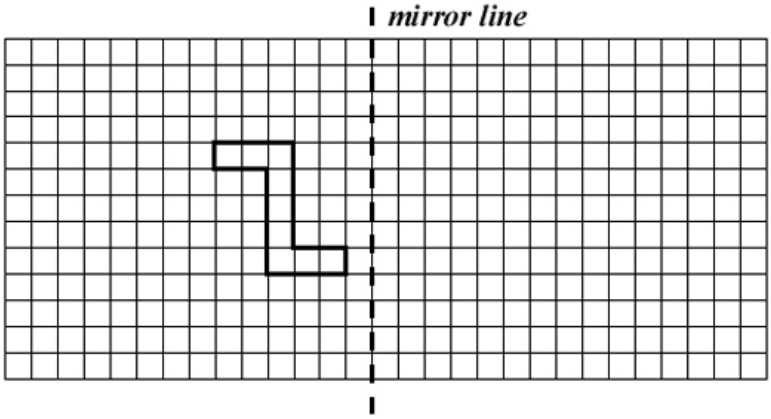

Draw the reflection of the shape in the mirror line.

b)

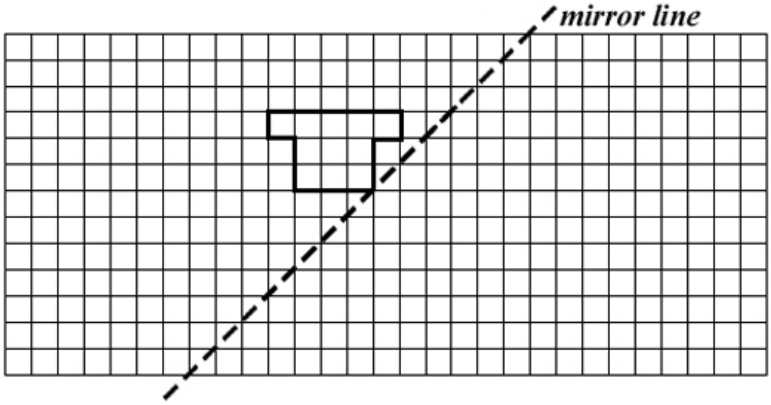

Draw the reflection of the shape in the mirror line.

c)

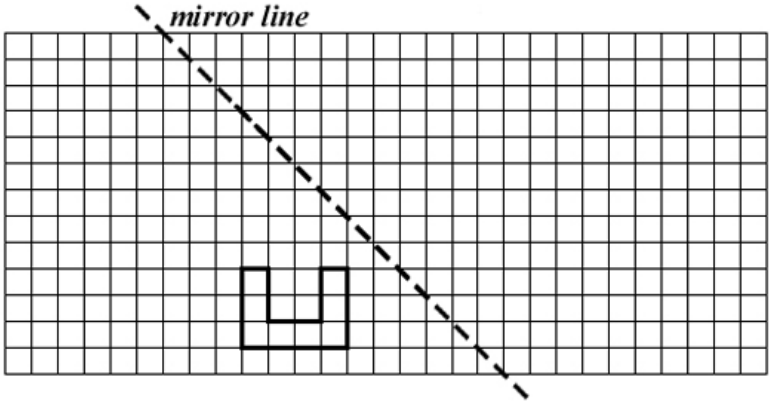

Draw the reflection of the shape in the mirror line.

Published on *Assessment Resource Banks* (https://arbs.nzcer.org.nz)