Rotating shapes

This task is about rotation.

The chart below shows some shapes, some rotation instructions, and how the shapes look after they have been rotated.
Fill in the gaps in the chart.

Original shape	Rotation instructions	Shape after rotation
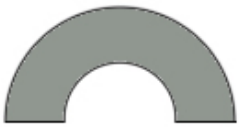	Rotate 180º →	
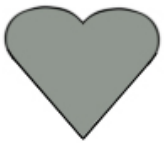	Rotate 360º →	
	Rotate 90º clockwise →	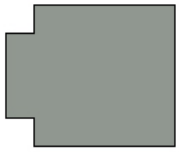
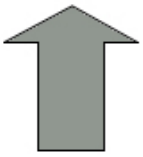		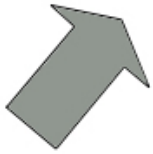
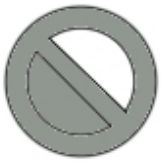		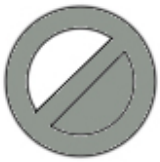

Published on *Assessment Resource Banks* (https://arbs.nzcer.org.nz)