Mirrors and symmetry

This task is about drawing lines of symmetry on shapes.

Practical task

Use a mirror to help you find the lines of symmetry.

Draw **all** the lines of symmetry on each of the following shapes.

a)

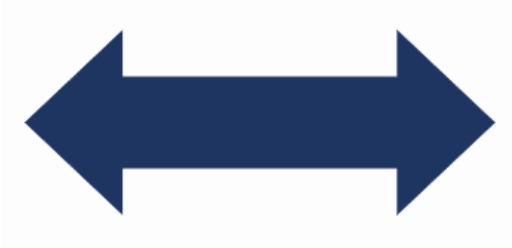

Draw **all** the lines of symmetry on the shape below.

b)

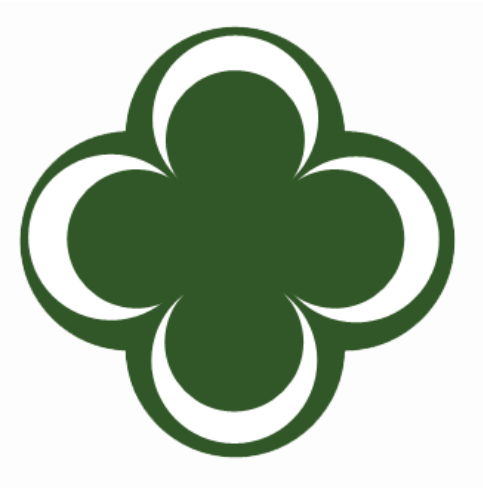

Draw **all** the lines of symmetry on the shape below.

c)

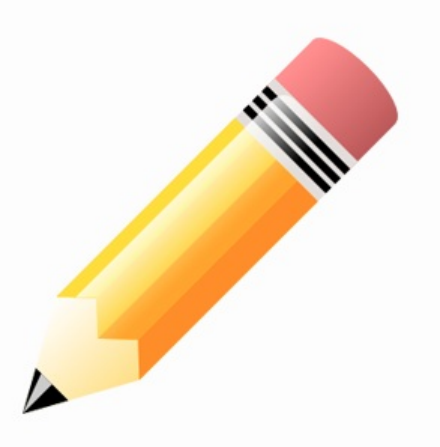

Draw **all** the lines of symmetry on the shape below.

d)

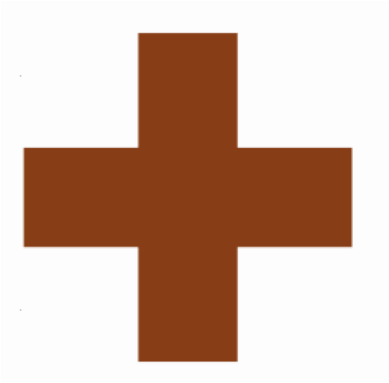

Draw **all** the lines of symmetry on the shape below.

e)

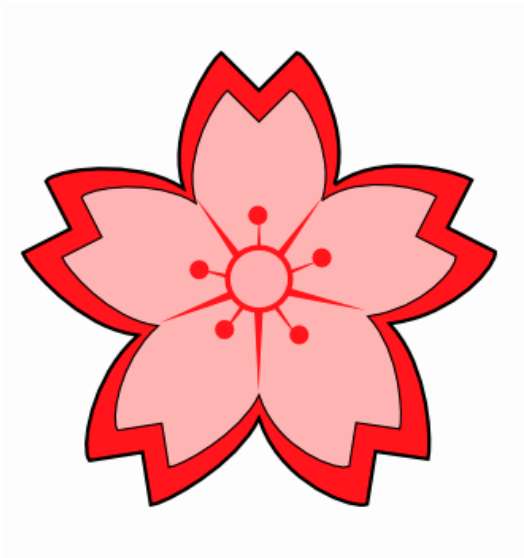

Draw **all** the lines of symmetry on the shape below.

f)

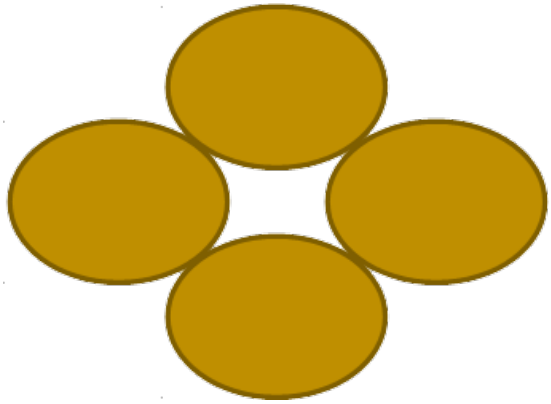

Draw **all** the lines of symmetry on the shape below.

Published on *Assessment Resource Banks* (https://arbs.nzcer.org.nz)