Drawing reflections II

This task is about drawing lines of symmetry.

a)

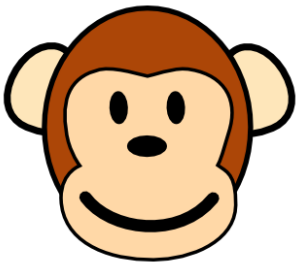

Draw the line of symmetry on the picture below.

b)

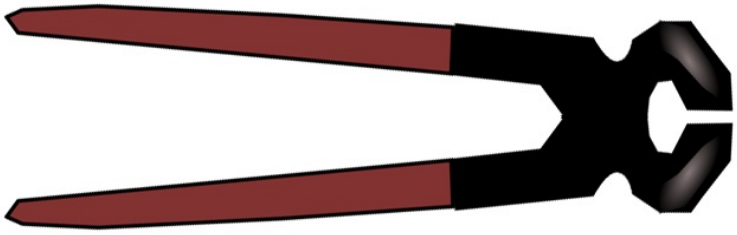

Draw the line of symmetry on the picture below.

c)

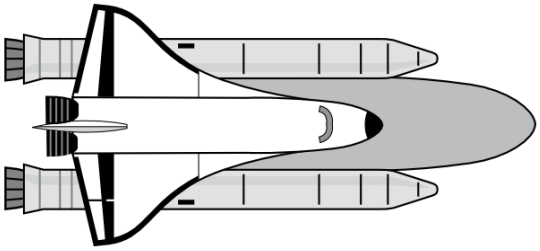

Draw the line of symmetry on the picture below.

d)

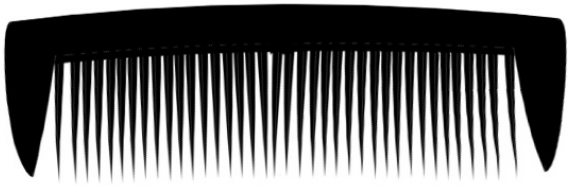

Draw the line of symmetry on the picture below.

Published on *Assessment Resource Banks* (https://arbs.nzcer.org.nz)