Tessellating patterns

This task is about drawing tessellating patterns.

Finish the following patterns by adding **eight** more of each shape.
The first one has been done for you.

Example:
Add **eight** more 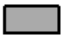 to this pattern.

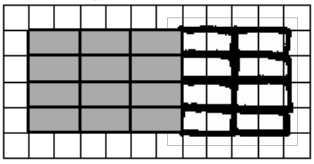

a) Add **eight** more 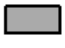 to this pattern.

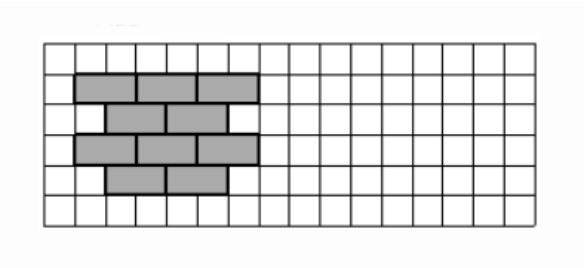

b) Add **eight** more 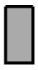 to this pattern.

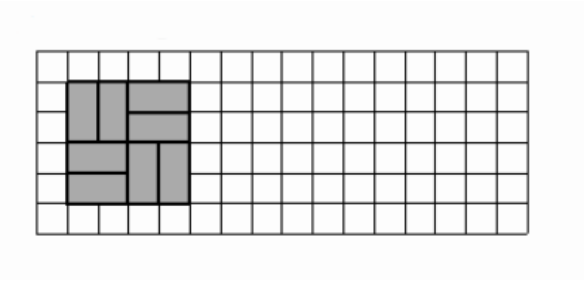

c) Add **eight** more 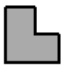 to this pattern.

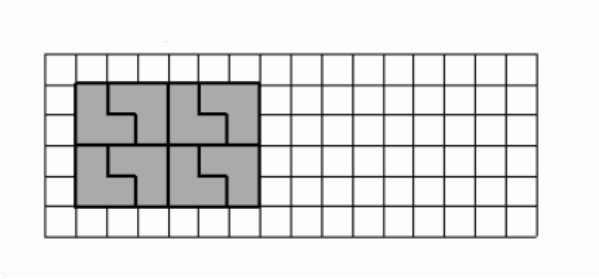

Published on *Assessment Resource Banks* (https://arbs.nzcer.org.nz)