Transforming patterns III

This task is about drawing the next few shapes of patterns.

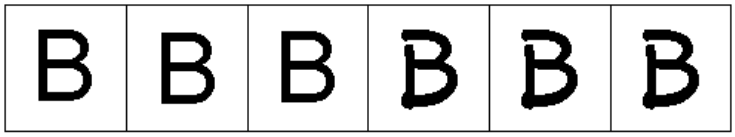

Draw in the **next** three shapes of each following pattern.
The first one has been done for you.

a)

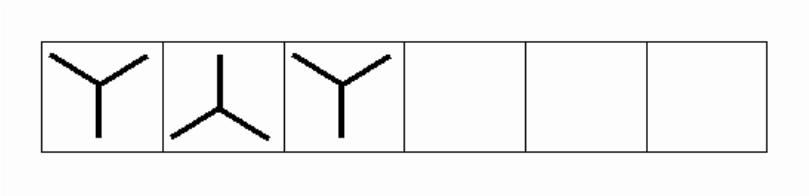

Draw in the next **three** shapes of the pattern below.

b)

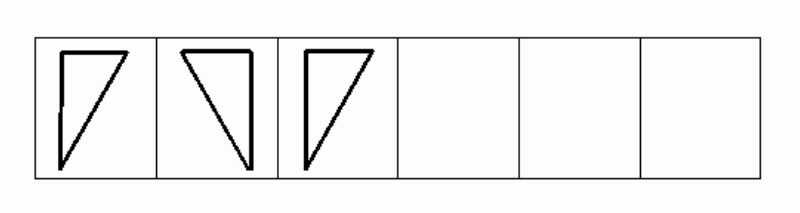

Draw in the next **three** shapes of the pattern below.

c)

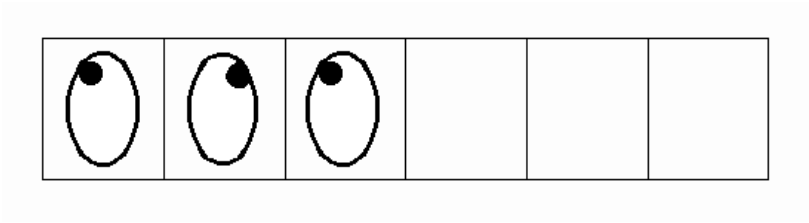

Draw in the next **three** shapes of the pattern below.

d)

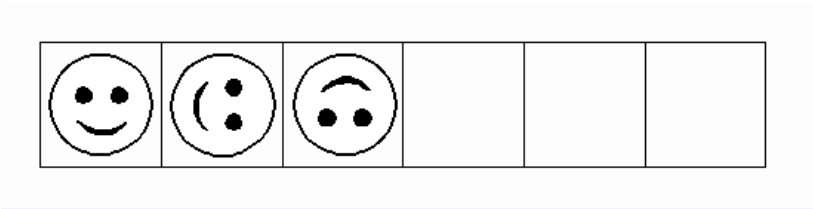

Draw in the next **three** shapes of the pattern below.

Published on *Assessment Resource Banks* (https://arbs.nzcer.org.nz)