Using the centre of enlargement

This task is about enlarging shapes on a grid.

a)

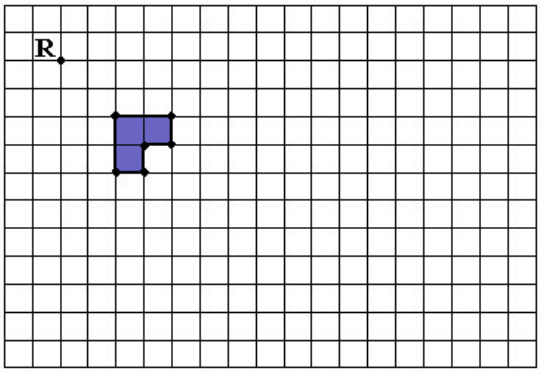

Enlarge the shape below by a scale factor of 2 from the centre of enlargement R.

b)

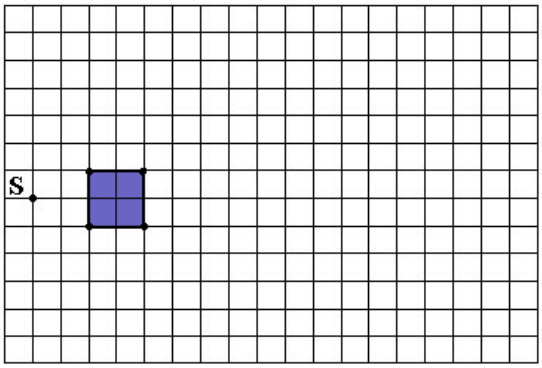

Enlarge the shape below by a scale factor of 4 from the centre of enlargement S.

c)

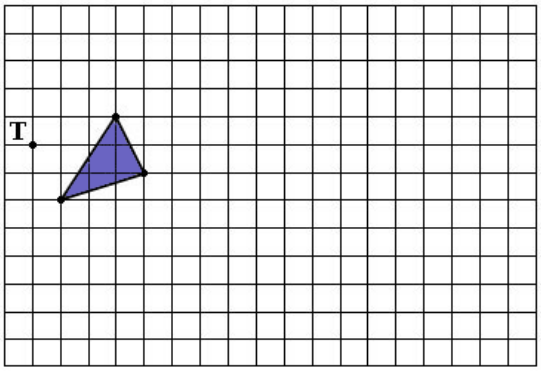

Enlarge the shape below by a scale factor of 3 from the centre of enlargement T.

Published on *Assessment Resource Banks* (https://arbs.nzcer.org.nz)