# Tessellating bricks

**This task is about tessellating shapes.**

Frankie built six different patterns out of bricks. Draw in **six or eight** bricks to keep each pattern going. An example has been done for you.

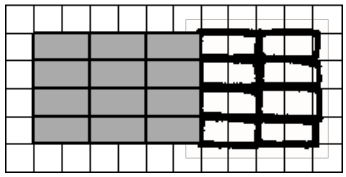

Example: **Eight** bricks have been added to the pattern.

a)

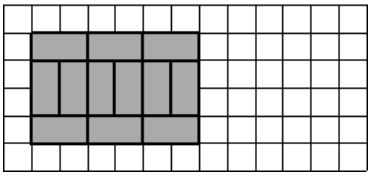

Add **eight** bricks to this pattern.

b)

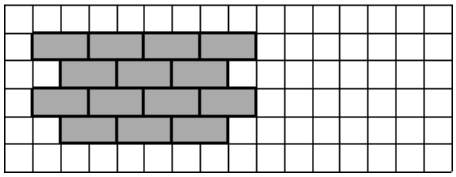

Add **eight** bricks to this pattern.

c)

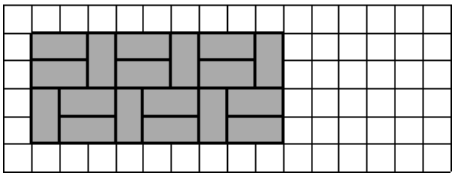

Add **six** bricks to this pattern.

d)

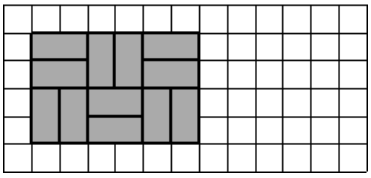

Add **eight** bricks to this pattern.

e)

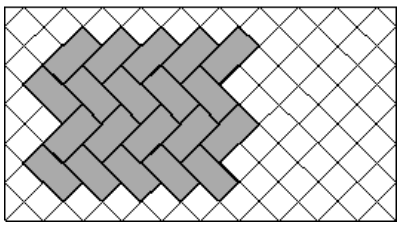

Add **eight** bricks to this pattern.

Published on *Assessment Resource Banks* (https://arbs.nzcer.org.nz)