How much of a full turn?

This task is about angles of rotation.

Through what fraction of a full turn (360°) about the centre of rotation (black dot) would each figure have to be rotated so it looks exactly the same (for example, a quarter turn)?

a)

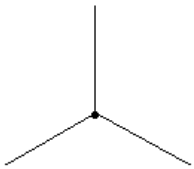

Rotation =

b)

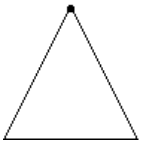

Rotation =

c)

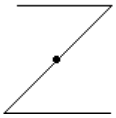

Rotation =

d)

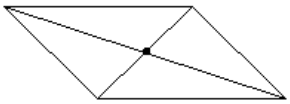

Rotation =

e)

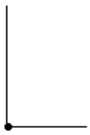

Rotation =

Published on *Assessment Resource Banks* (https://arbs.nzcer.org.nz)