Cutting triangles

This task is about working out what a sheet of paper will look like when it is folded and has shapes cut from it.

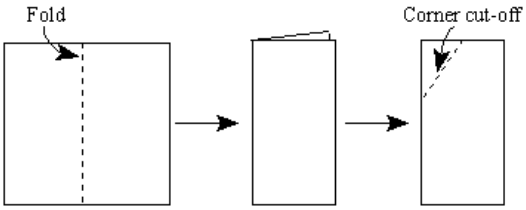

a)

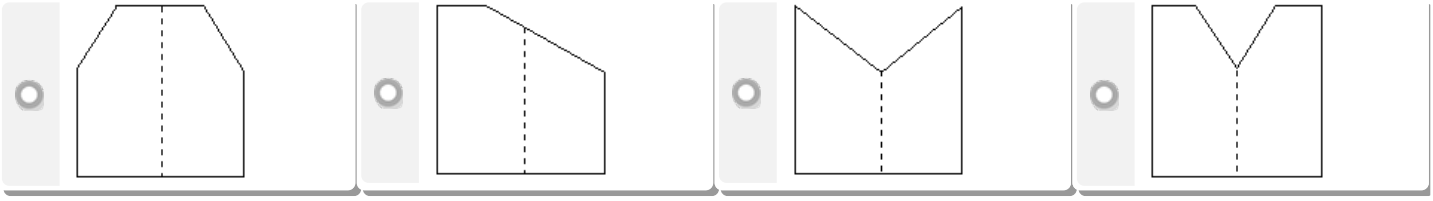

A sheet of paper is folded in half and the corner is cut off.
What will the sheet look like when it is unfolded?

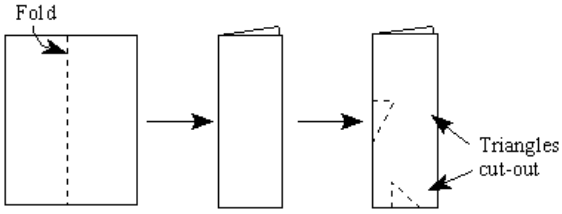

b)

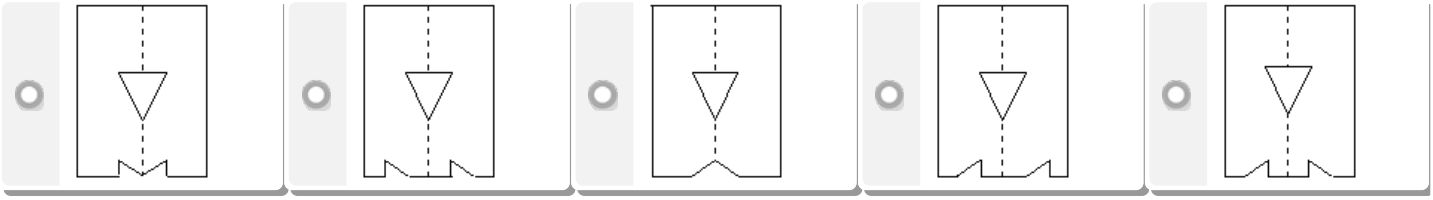

A sheet of paper is folded in half and **two** triangles are cut out as shown.
What will the sheet look like when it is unfolded?

Published on *Assessment Resource Banks* (https://arbs.nzcer.org.nz)