Reflecting shapes

This task is about drawing reflections of shapes.

a)

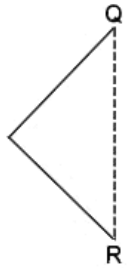

Draw in the reflection of the shape below. The dashed line, QR, is the mirror line.

b)

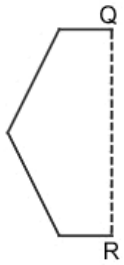

Draw in the reflection of the shape below. The dashed line, QR, is the mirror line.

c)

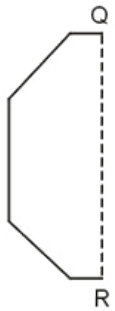

Draw in the reflection of the shape below. The dashed line, QR, is the mirror line.

Published on *Assessment Resource Banks* (https://arbs.nzcer.org.nz)