Reflecting figures

This task is about drawing reflections.

a)

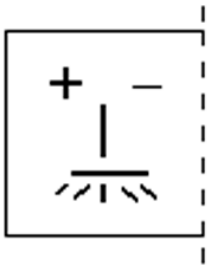

Draw the reflection of the figure below. The dotted line is the reflection line.

b)

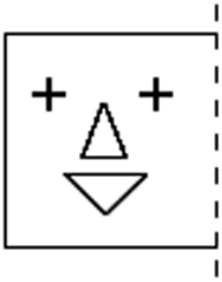

Draw the reflection of the figure below. The dotted line is the reflection line.

c)

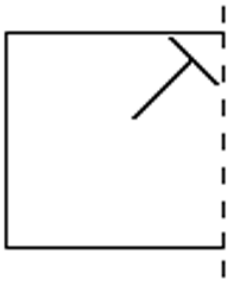

Draw the reflection of the figure below. The dotted line is the reflection line.

d)

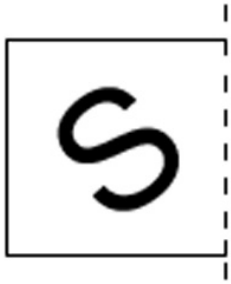

Draw the reflection of the figure below. The dotted line is the reflection line.

Published on *Assessment Resource Banks* (https://arbs.nzcer.org.nz)