Angle properties of four shapes

This task is about properties of angles.

Fill in the table below to describe each shape in terms of its angle properties. The first shape has been done for you.

	Shape	Comment on the angle property
	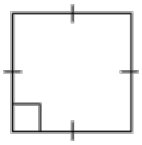	All angles are equal.
a)	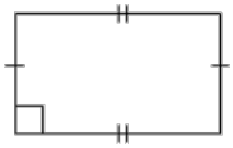	
b)	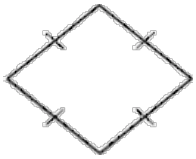	
c)	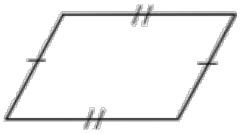	
d)	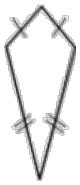	

Published on *Assessment Resource Banks* (https://arbs.nzcer.org.nz)