Geometry items II

Questions/instructions:

1.

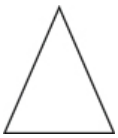

Draw a line of symmetry on the triangle.

2. Which of the following has the same shape as a cylinder?

   a. An egg
   b. A book
   c. A basketball
   d. A can of soup

3.

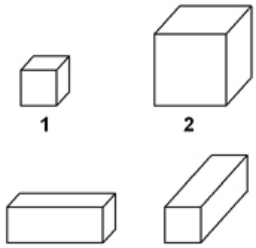

Which are cubes?

   a. All of them
   b. 1 and 2 only
   c. 1 only
   d. 3 and 4 only

4.

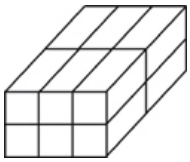

Which shows how many small blocks there are?

   a. 3 × 3 × 2
   b. 2 × 2 × 2
   c. 3 × 3 × 3
   d. 3 × 2 × 2

5.

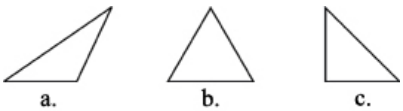

Which triangle has a right angle?

6.

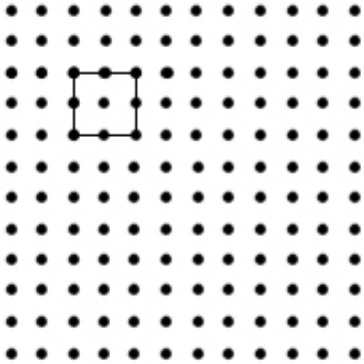

Draw 1 bigger square and 1 smaller square.

7.

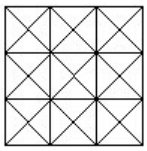

Colour in one of the smallest squares.

8.

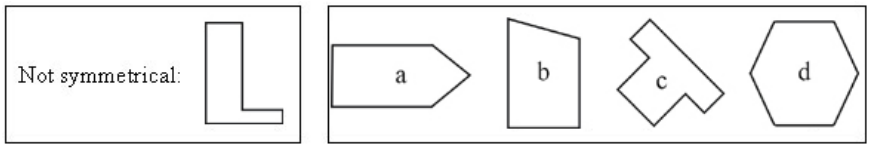

Draw a ring around each shape that is symmetrical.

Published on *Assessment Resource Banks* (https://arbs.nzcer.org.nz)