Drawing isometric block towers

This task is about drawing 3-D shapes with isometric paper.

a)

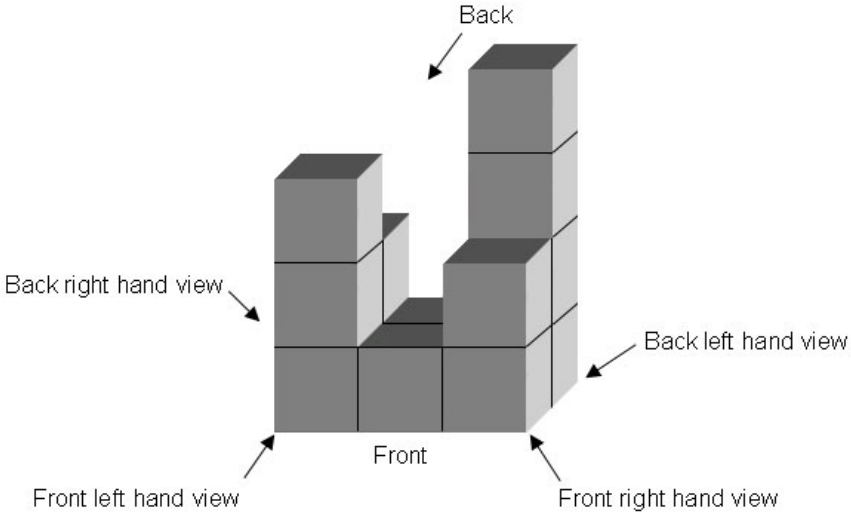

Construct the 3-dimensional shape shown below, using multi-link cubes.

Get your 3-dimensional shape checked by your teacher before you continue.
(Tick box once checked.)

b)

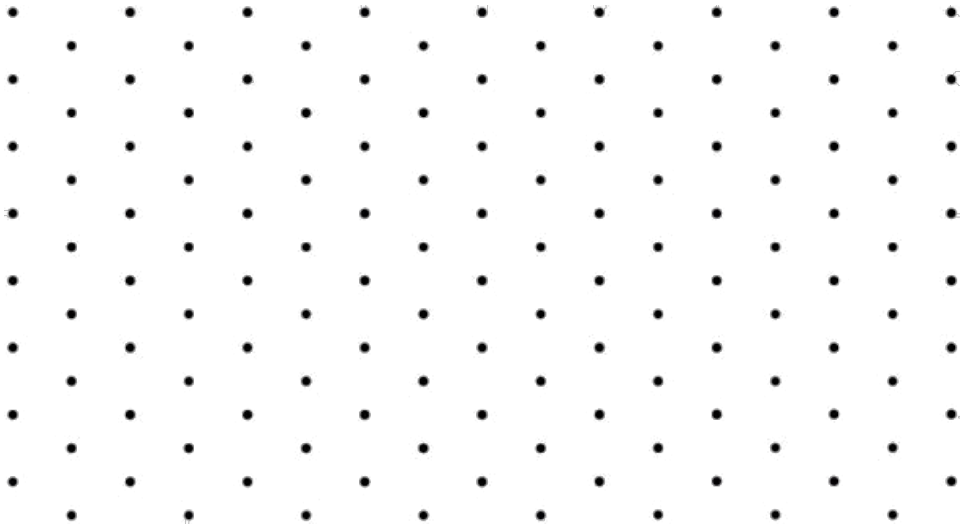

i) Draw the shape when viewed from the front right-hand corner onto the isometric paper below.

ii)

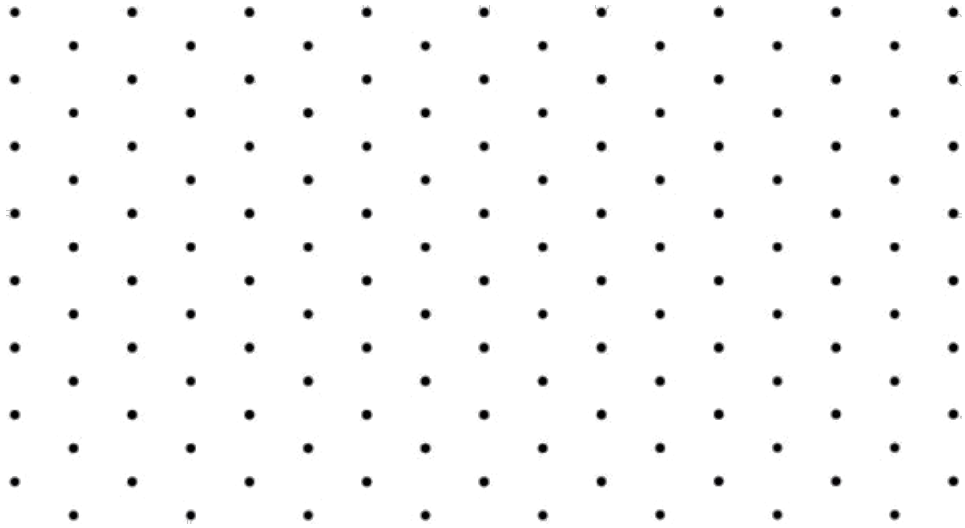

Draw the shape when viewed from the front left-hand corner onto the isometric paper below.

iii)

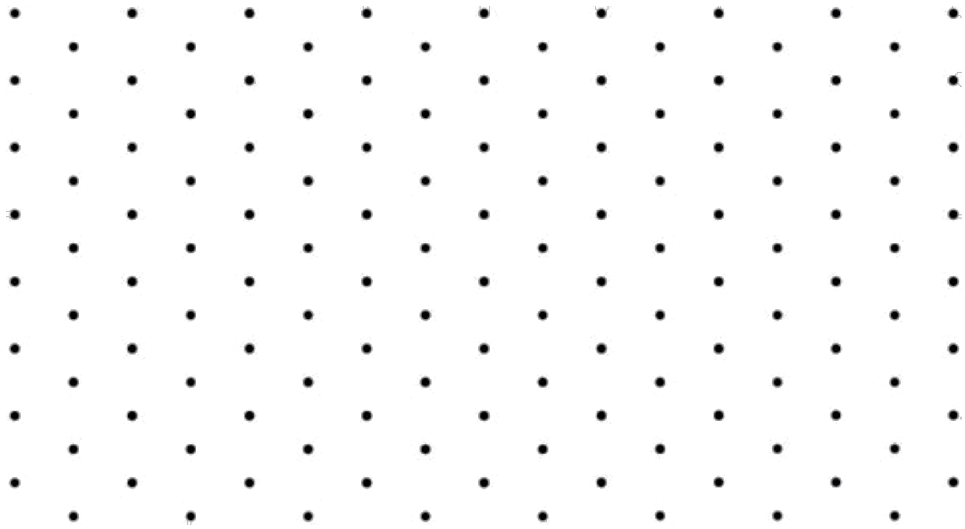

Draw the shape when viewed from the back left-hand corner onto the isometric paper below.

iv)

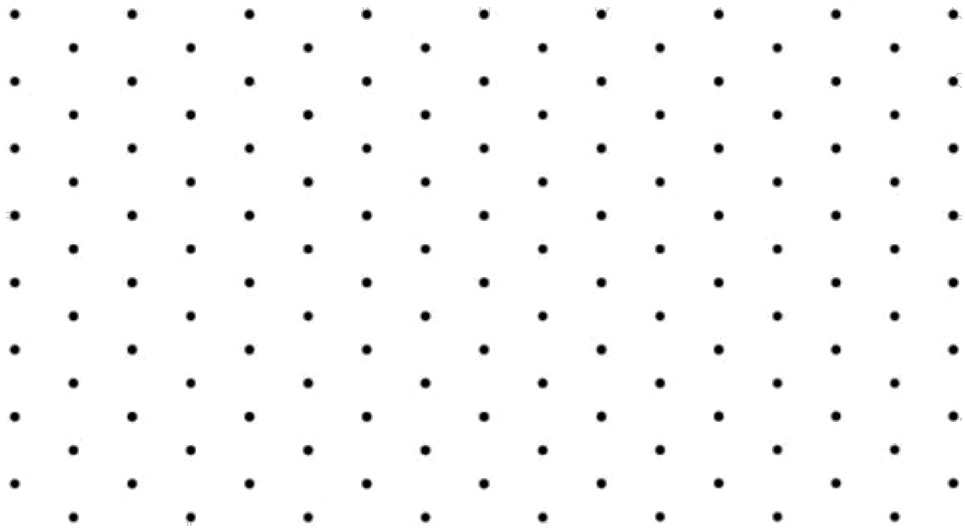

Draw the shape when viewed from the back right-hand corner onto the isometric paper below.

Published on *Assessment Resource Banks* (https://arbs.nzcer.org.nz)