Corners, faces and edges III

This task is about faces, edges and vertices of 3-dimensional shapes.

a)

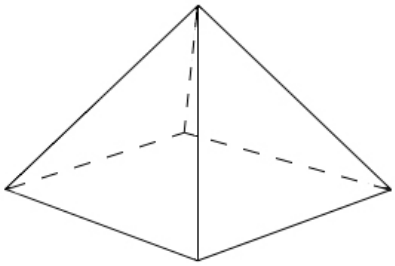

i) Circle one corner only on the shape above.

ii) Altogether, how many corners does this shape have? _____

b)

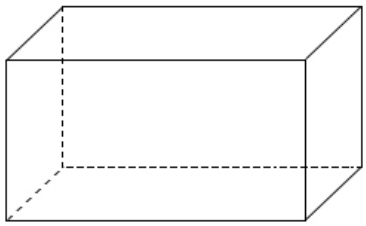

i) Circle one face only on the shape above.

ii) Altogether, how many faces does this shape have? _____

c)

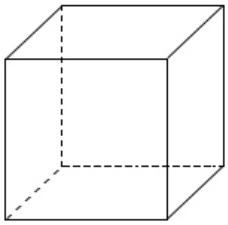

i) Circle one edge only on the shape above.

ii) Altogether, how many edges does this shape have? _____

Published on *Assessment Resource Banks* (https://arbs.nzcer.org.nz)