# Draw a line

**This task is about parallel and right angled lines.**

a) For each of the following four questions, draw a **parallel** line to the line drawn on the grid.

i)

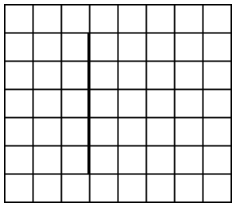

Draw a parallel line on the grid.

ii)

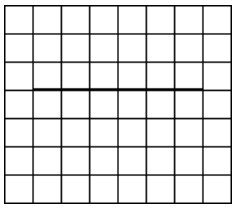

Draw a parallel line on the grid.

iii)

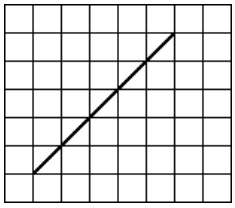

Draw a parallel line on the grid.

iv)

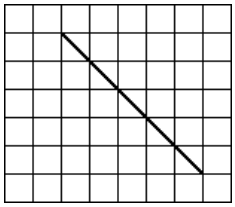

Draw a parallel line on the grid.

b) For each of the following four questions, draw a line that it at **right angles** to the line drawn on the grid.

i)

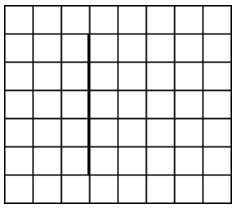

Draw a another line that is right angles to the line on the grid.

ii)

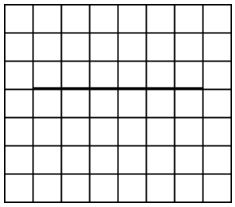

Draw a another line that is at **right angles** to the line on the grid.

iii)

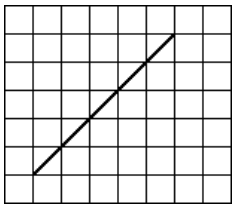

Draw a another line that is at **right angles** to the line on the grid.

iv)

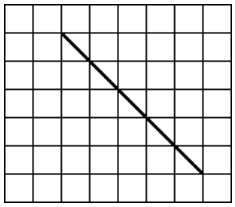

Draw a another line that is at **right angles** to the line on the grid.

Published on *Assessment Resource Banks* (https://arbs.nzcer.org.nz)