Counting all faces

This task is about counting the faces on 3-dimensional shapes.

Count the total number of faces on each of these shapes.
Remember to include all the faces around the back and underneath each shape.
One face on each shape has been shaded.

a)

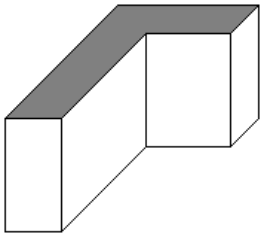

Number of faces =

b)

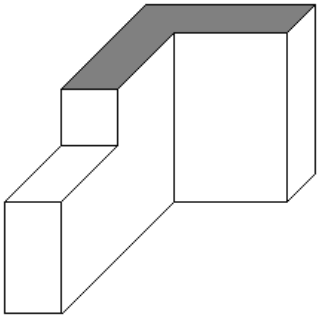

Number of faces =

c)

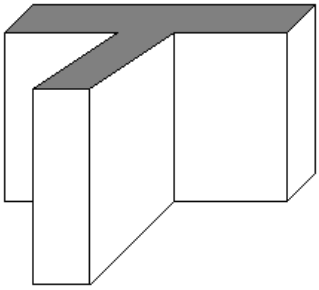

Number of faces =

Published on *Assessment Resource Banks* (https://arbs.nzcer.org.nz)