Folded nets

This task is about choosing which nets fold to make a given 3-D shape.

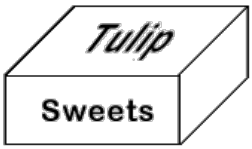

a) Which of the nets below can be folded to make the shape shown above? *(Select one)*

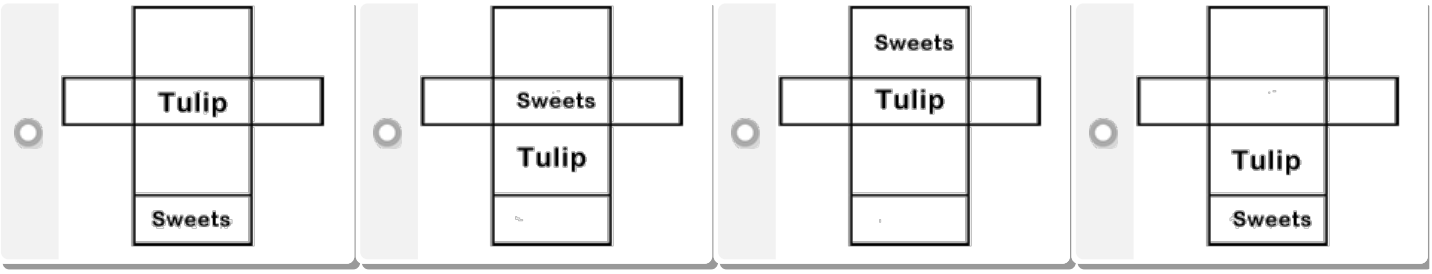

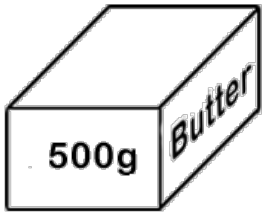

b) Which of the nets below can be folded to make the shape shown above? *(Select one)*

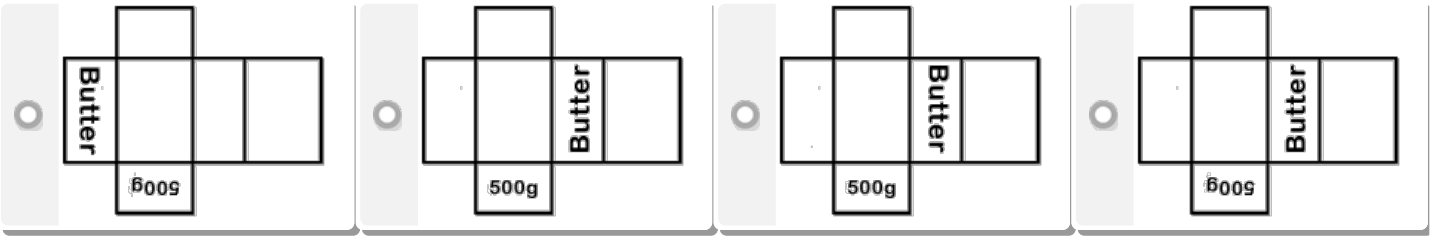

Published on *Assessment Resource Banks* (https://arbs.nzcer.org.nz)