Drawing 3-d Shapes II

This task is about making shapes from nets, and drawing views of 3-D shapes.

Practical task

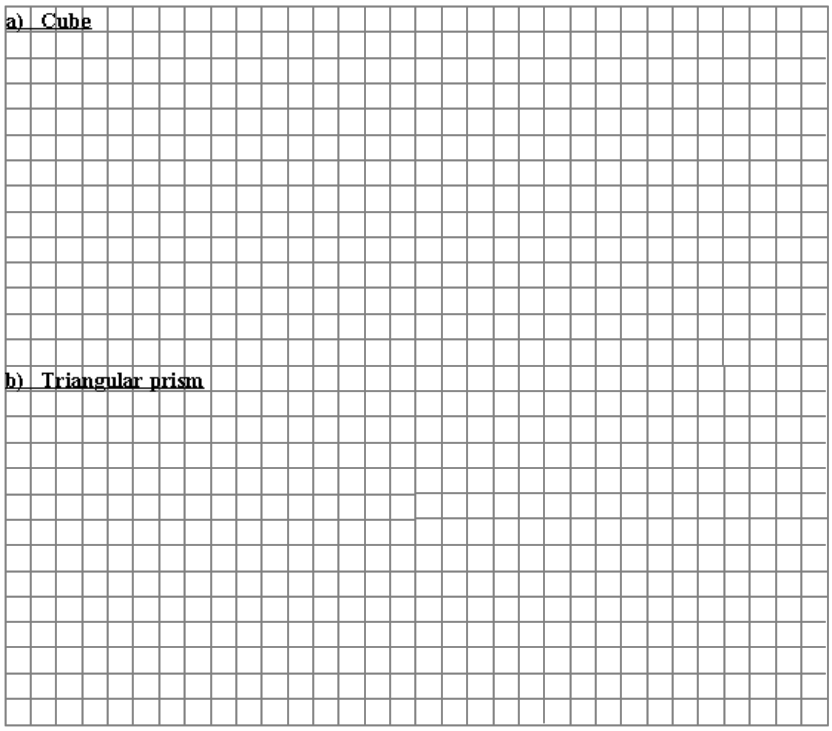

Look at the models of the cube and the triangular prism.

Draw an accurate picture of each shape in the box below.

Template of Cube

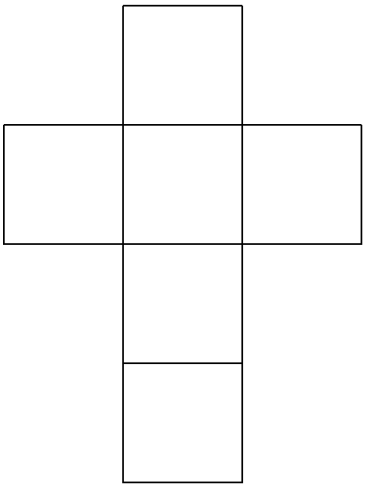

Template of Triangular Prism

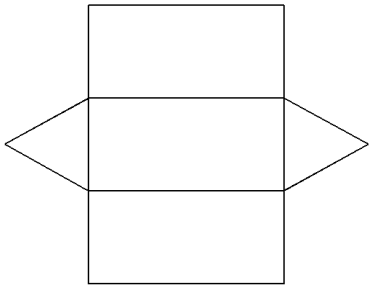

Published on *Assessment Resource Banks* (https://arbs.nzcer.org.nz)