Types of angles

This task is about different types of angles.

Choose the correct picture for each of the following angles

i)

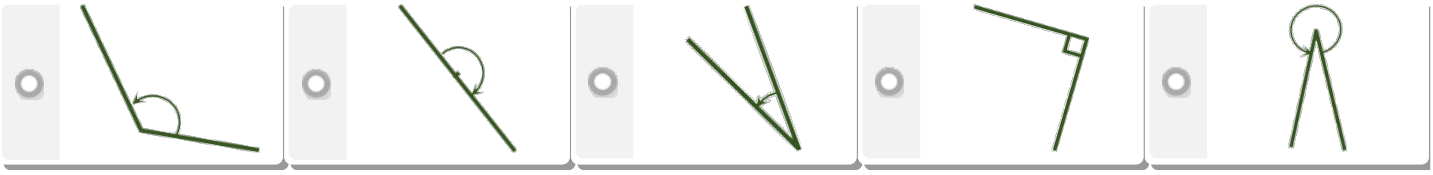

Right Angle

ii)

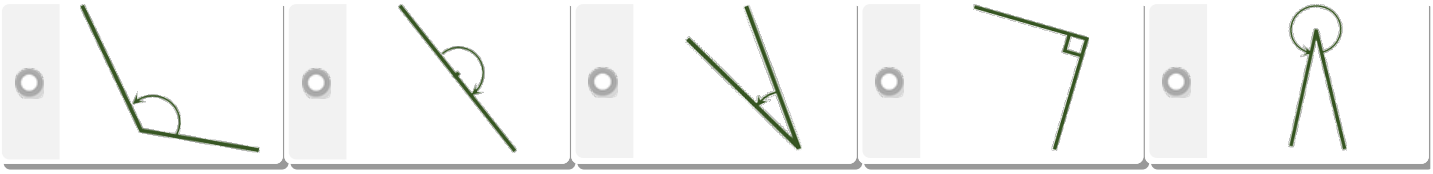

Reflex Angle

iii)

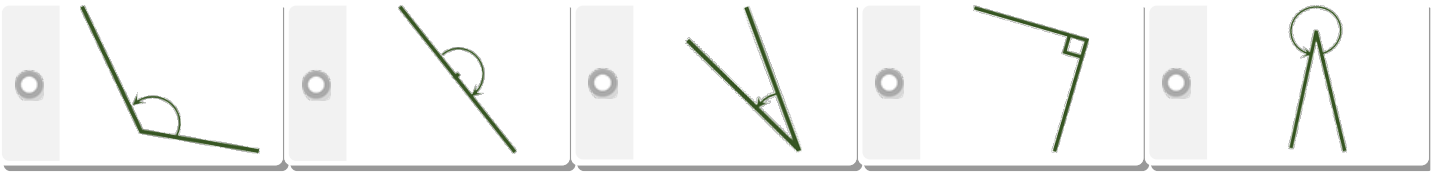

Straight Angle

iv)

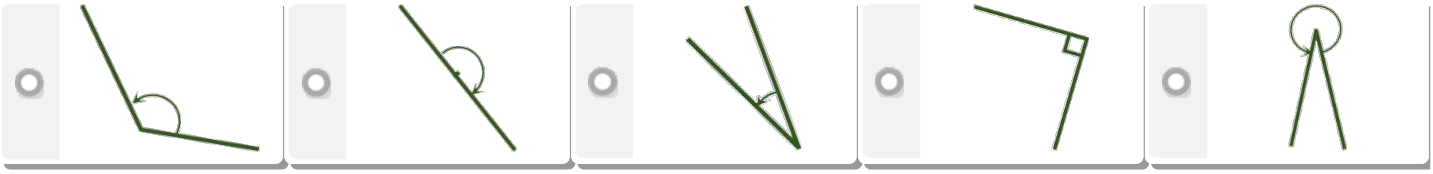

Obtuse Angle

b)

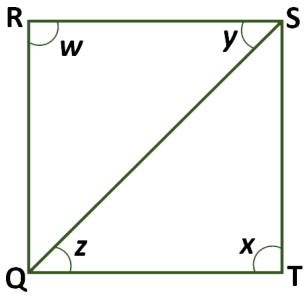

In the shape below, the angle marked '***w***' can be written as ∠QRS.
Name the other 3 angles marked in the shape.

i) $x =$ ∠

ii) $y =$ ∠

iii) $z =$ ∠

Published on *Assessment Resource Banks* (https://arbs.nzcer.org.nz)