Different views II

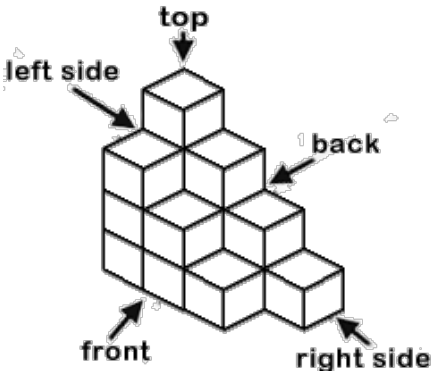

This task is about views of a 3-D shape.

On the grids below draw what this shape would look like if you were looking at it from the front, back, left side, right side, and top.

front

a)

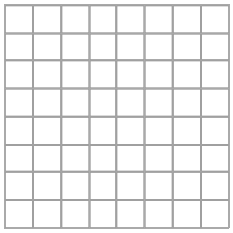

right side

d)

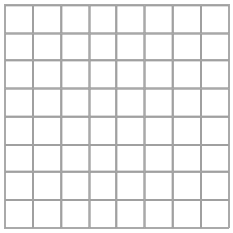

back

b)

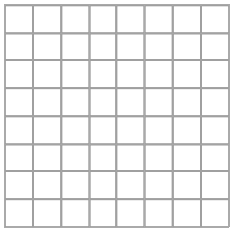

top

e)

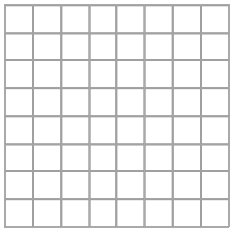

left side

c)

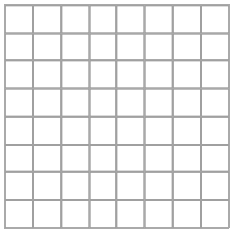

Published on *Assessment Resource Banks* (https://arbs.nzcer.org.nz)