Isometric drawing

This task is about drawing 3-dimensional shapes from 2-dimensional plans.

The 2-dimensional plan has been drawn as a 3-dimensional shape on isometric paper.
The numbers on the plan show how high the blocks are stacked.

2-dimensional plan

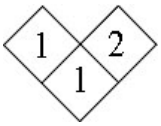

3-dimensional shape

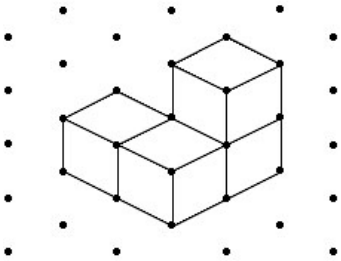

For each plan below draw its 3-dimensional shape.

a) 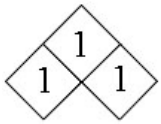

b) 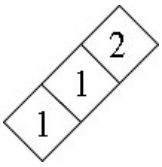

c) 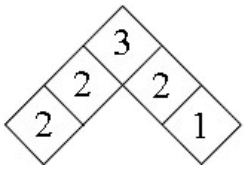

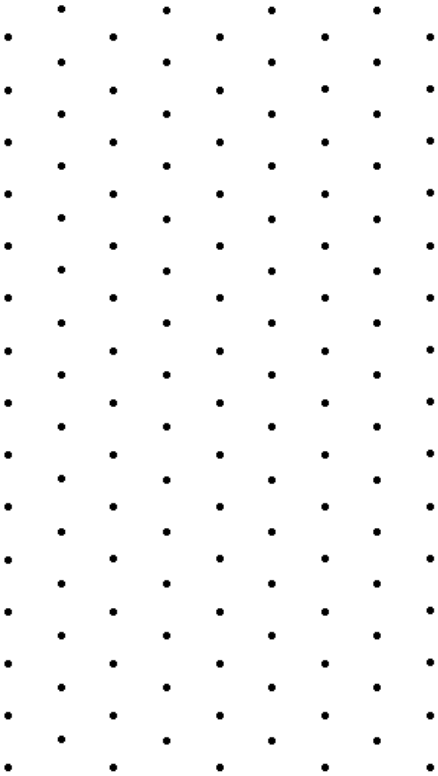

Published on *Assessment Resource Banks* (https://arbs.nzcer.org.nz)