Working out angles

This task is about working out unknown angles in different shapes.

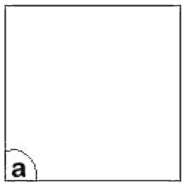

This shape is a square.

What is the size in degrees, of the angle marked 'a'? degrees

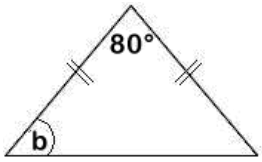

The marked sides of this triangle are equal in length.

What is the size in degrees, of the angle marked 'b'? degrees

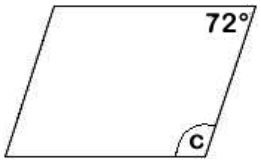

This shape is a parallelogram.

What is the size in degrees, of the angle marked 'c'? degrees

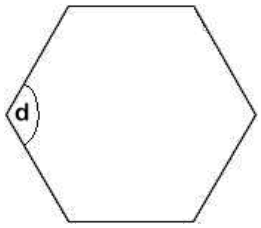

This shape is a hexagon with equal sides.

What is the size in degrees, of the angle marked 'd'? degrees

Published on *Assessment Resource Banks* (https://arbs.nzcer.org.nz)