Puzzling shapes III

This task is about showing how to make a large shape out of four smaller shapes.

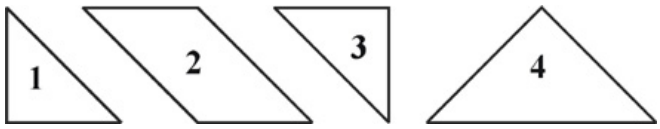

These four pieces of a puzzle can be used to make different shapes.

Show how you could make each of the shapes below by using any **two** of the pieces above.

a) Draw lines on the shapes to show where each of the two pieces will fit. An example has been done.

Example:

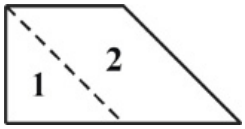

i)

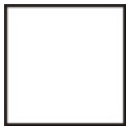

ii)

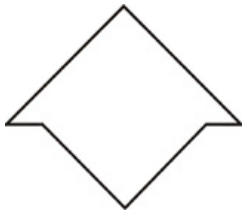

b) Show how you could make each of these shapes below by using any **three** of the pieces above.

i)

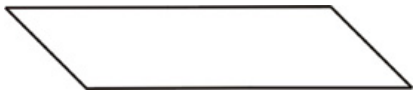

ii)

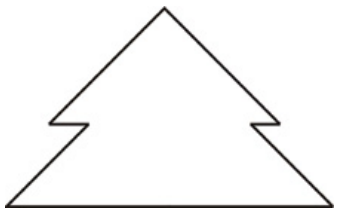

Published on *Assessment Resource Banks* (https://arbs.nzcer.org.nz)