Puzzling shapes II

This task is about showing how to make a large shape out of four smaller shapes.

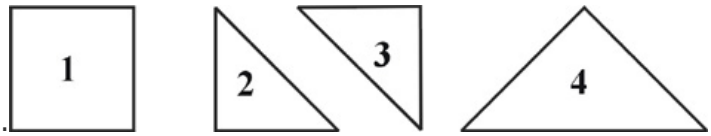

These four pieces of a puzzle can be used to make different shapes.

Show how you could make each of the shapes below by using **all four** of the pieces above. Draw lines on the shapes below to show where each of the four pieces will fit. An example has been done.

Example:

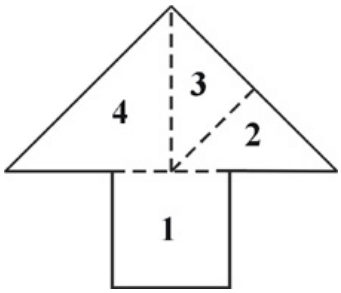

a)

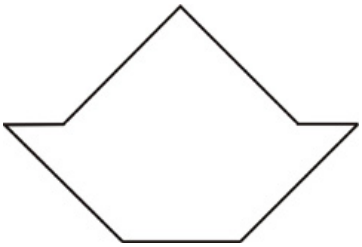

b)

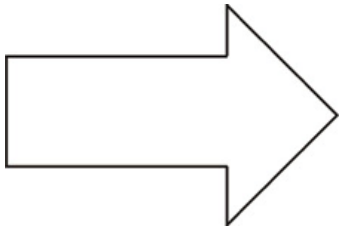

c)

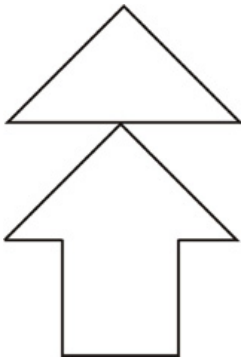

d)

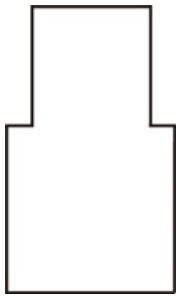

Published on *Assessment Resource Banks* (https://arbs.nzcer.org.nz)