Number pairs

This task is about writing different number sentences with the same answer.

a) Write four different pairs of numbers that add to 8.

____ + ____ = 8

____ + ____ = 8

____ + ____ = 8

____ + ____ = 8

b) Write four different pairs of numbers that add to 17.

17 = ____ + ____

17 = ____ + ____

17 = ____ + ____

17 = ____ + ____

c) Write four pairs of numbers to make these number sentences equal 7.

____ – ____ = 7

____ – ____ = 7

____ – ____ = 7

____ – ____ = 7

Published on *Assessment Resource Banks* (https://arbs.nzcer.org.nz)