# Running styles

**This task is about reading information off a graph.**

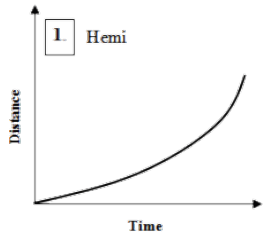

The following graphs show how four people ran in a race.

a)

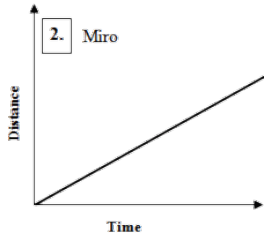

Write down a description of how Hemi ran the race.

b)

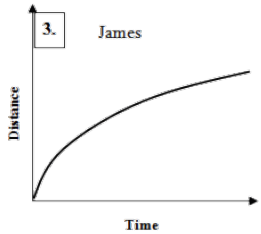

Write down a description of how Miro ran the race.

c)

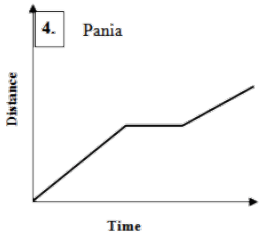

Write down a description of how James ran the race.

d) Write down a description of how Pania ran the race.

Published on *Assessment Resource Banks* (https://arbs.nzcer.org.nz)